Capacity charts

Grade 4 Measurement Worksheet

Complete the chart by drawing the correct number of measures.

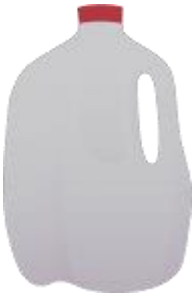
1 gallon

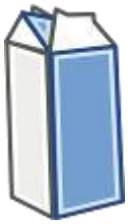
1 quart

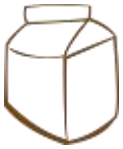
1 pint

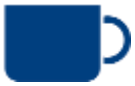
1 cup

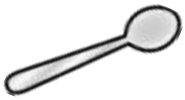
1 tablespoon

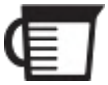
1 ounce

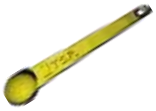
1 teaspoon

Example:

1 ounce 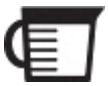 = 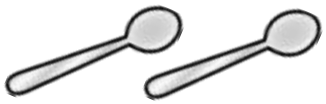 tablespoons

1. 1 tablespoon	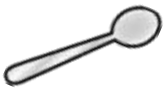	=	teaspoons
2. 1 cup	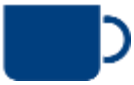	=	ounces
3. 1 pint	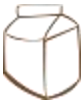	=	cups
4. 1 quart	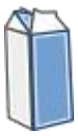	=	pints
5. 1 gallon	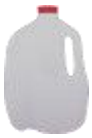	=	quarts

© www.k5learning.com

Answers

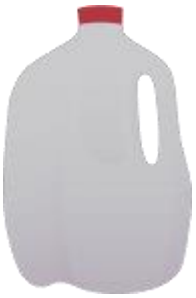

1 gallon

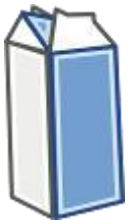

1 quart

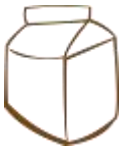

1 pint

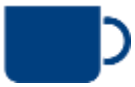

1 cup

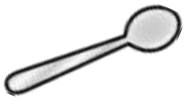

1 tablespoon

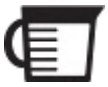

1 ounce

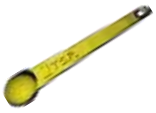

1 teaspoon

Example:

1 ounce 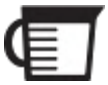 = 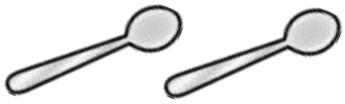 tablespoons

1. 1 tablespoon	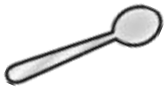	=	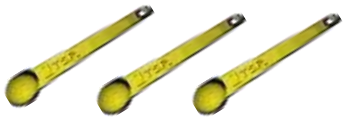	teaspoons
2. 1 cup	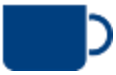	=	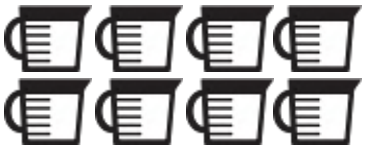	ounces
3. 1 pint	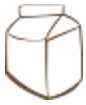	=	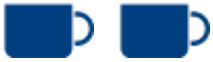	cups
4. 1 quart	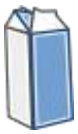	=	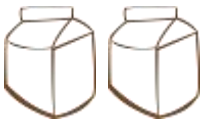	pints
5. 1 gallon	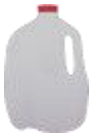	=	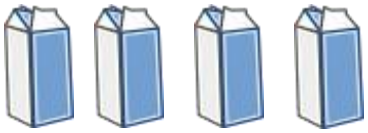	quarts

© www.k5learning.com