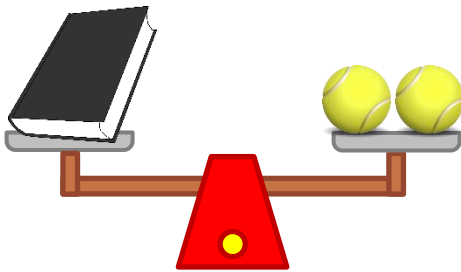


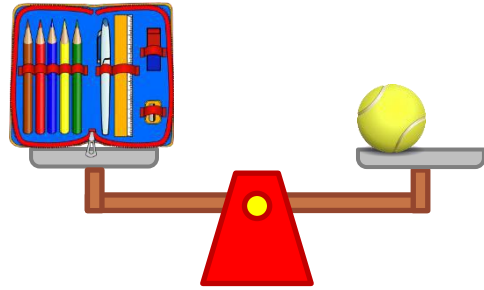
# Measuring weight in ounces

## Grade 2 Measurement Worksheet

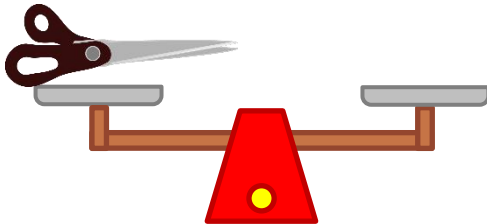
A tennis ball weighs **2 ounces**. Draw tennis balls to balance the scales.




The book weighs 8 oz.



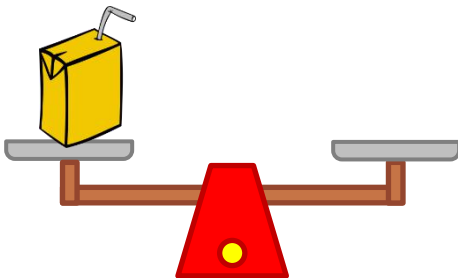
The pencil case weighs 4 oz.




The pair of scissors weighs 4 oz.



The soap bottle weighs 14 oz.



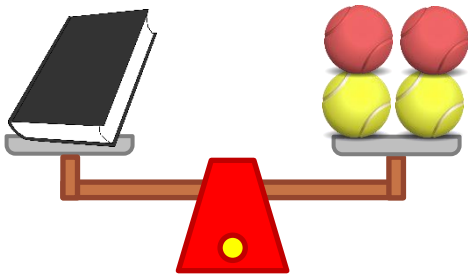
The juice box weighs 2 oz.



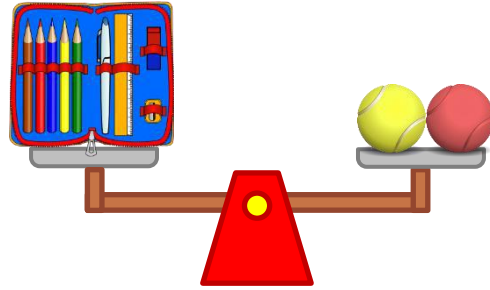
The bird weighs 6 oz.

Which is the heaviest object? \_\_\_\_\_

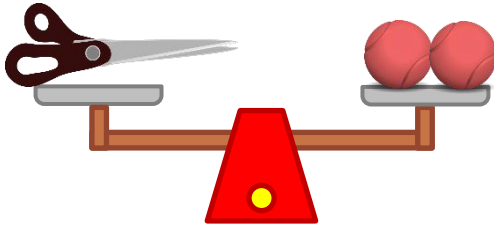
## Answers



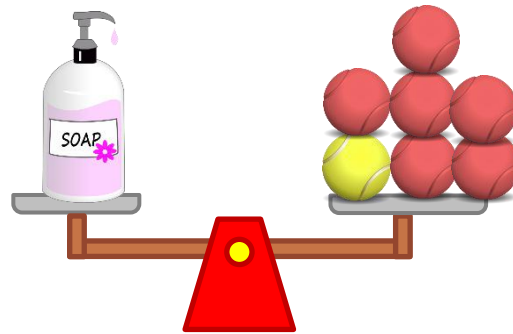
The book weighs 8 oz.



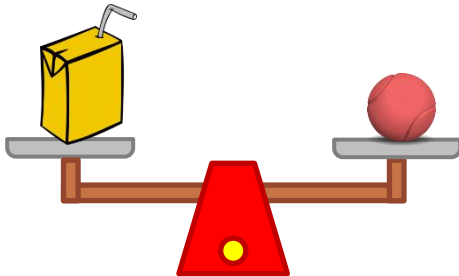
The pencil case weighs 4 oz.




The pair of scissors weighs 4 oz.



The soap bottle weighs 14 oz.



The juice box weighs 2 oz.



The bird weighs 6 oz.

Which is the heaviest object?

**The soap bottle is the heaviest.**