Measure lengths in non-standard units and inches

Grade 2 Measurement Worksheet

Use an AA battery 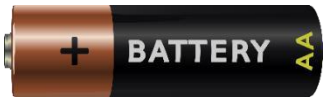

and an inch ruler to measure the lengths of **real** household objects.

Object	Measurement (round to the nearest battery or inch)
Lamp 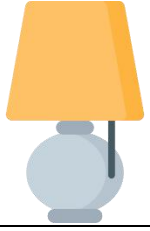	_____batteries _____inches
Placemat 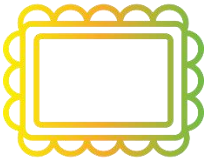	_____batteries _____inches
Mirror 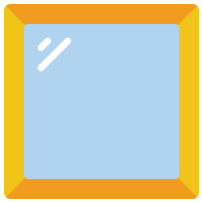	_____batteries _____inches
Hanger 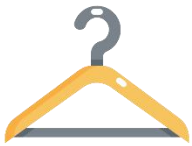	_____batteries _____inches

Object	Measurement (round to the nearest battery or inch)
Pillow 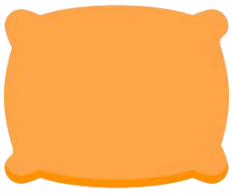	_____batteries _____inches
Flashlight 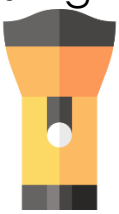	_____batteries _____inches
Key 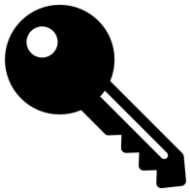	_____batteries _____inches
Spoon 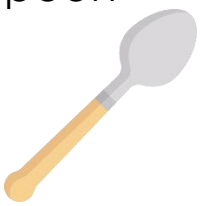	_____batteries _____inches

Which item was the longest?	Answer: _____

© www.k5learning.com