Measure lengths in non-standard units and cm

Grade 2 Measurement Worksheet

Use an AA battery 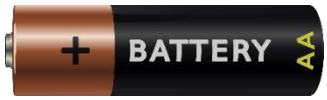

and a centimeter ruler to measure the lengths of **real** school objects.

Object	Measurement (round to the nearest battery or centimeter)
Lamp 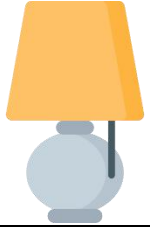	_____batteries _____centimeters
Placemat 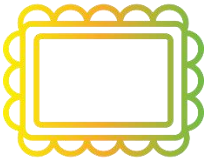	_____batteries _____centimeters
Mirror 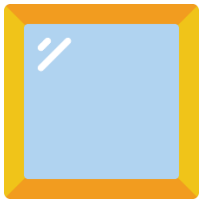	_____batteries _____centimeters
Hanger 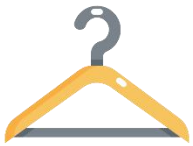	_____batteries _____centimeters

Object	Measurement (round to the nearest battery or centimeter)
Pillow 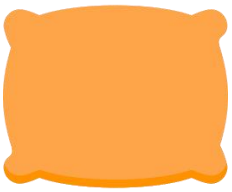	_____batteries _____centimeters
Flashlight 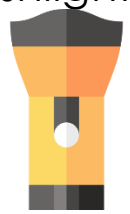	_____batteries _____centimeters
Key 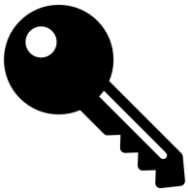	_____batteries _____centimeters
Spoon 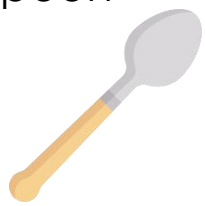	_____batteries _____centimeters

Which item was the longest?	Answer: _____

© www.k5learning.com