Subtract vegtables

Grade 1 Subtraction Worksheet

Some vegtables are taken away.

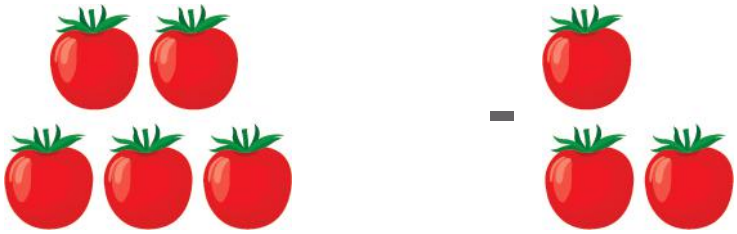

Write the subtraction sentence in the box. Answer it!

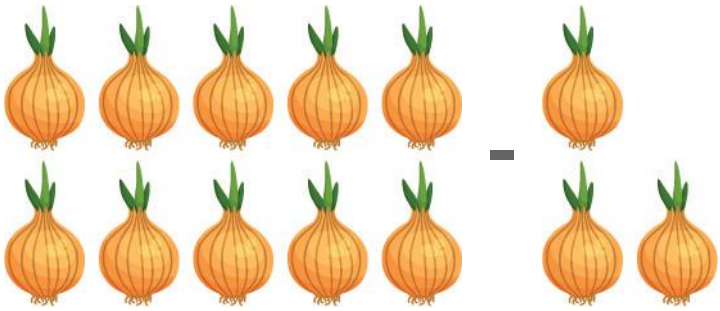

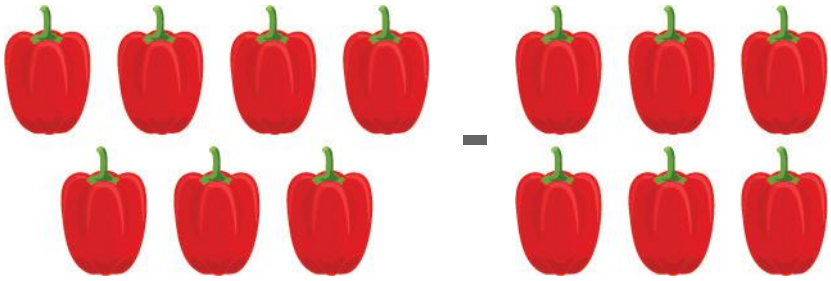

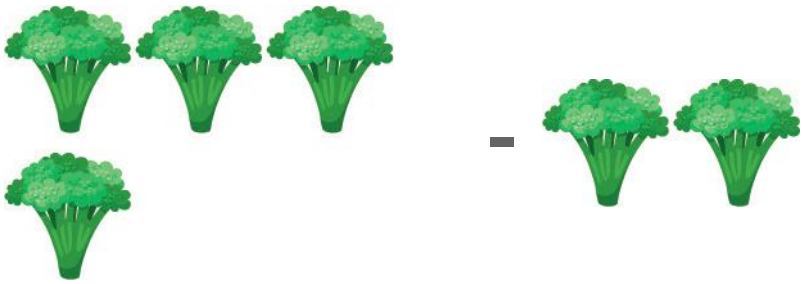

© www.k5learning.com

Subtract vegtables

Answers:

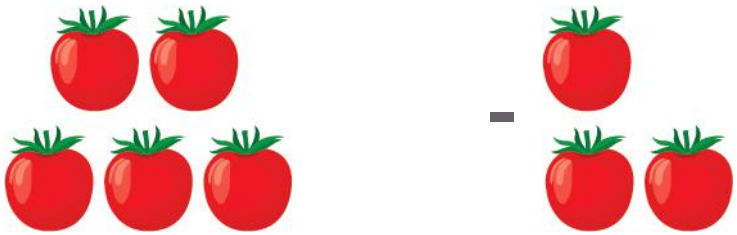

5 - 3 = 2

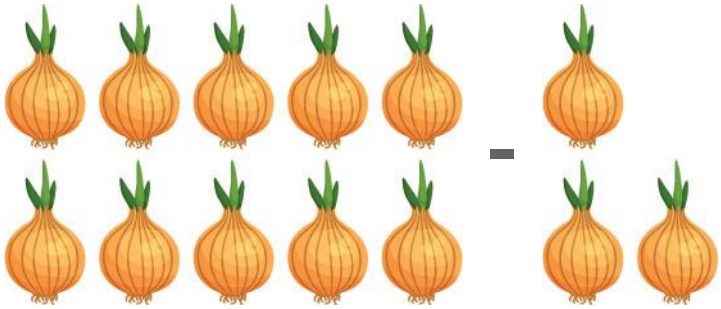

10 - 3 = 7

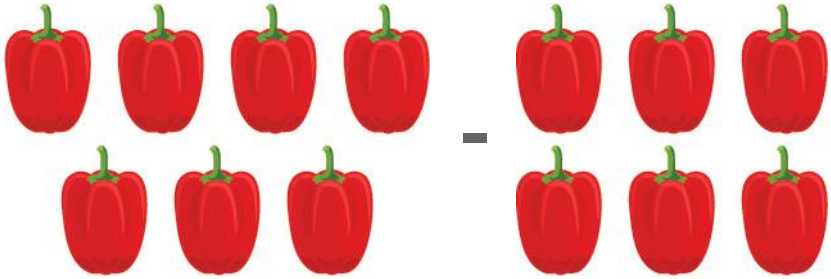

8 - 6 = 2

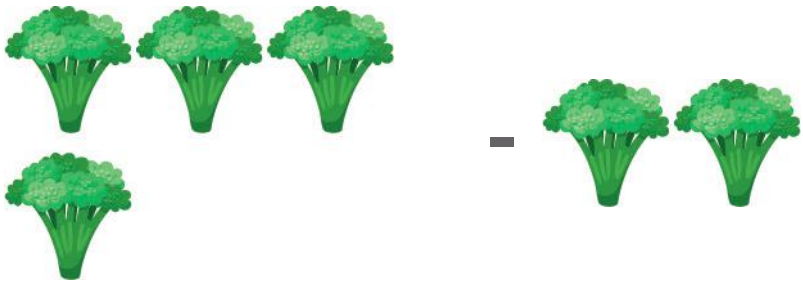

4 - 2 = 2

© www.k5learning.com