Subtraction using pictures

Grade 1 Subtraction Worksheet

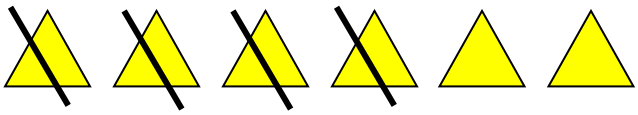

Count the circles. Write the total. Then, cross out circles according to the equation, and write the difference.

Total: 6

6 - 4 = 2

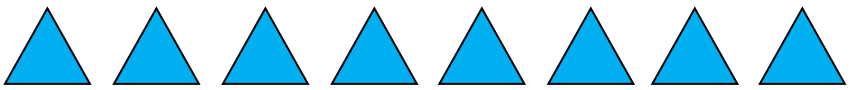

Total: _____

8 - 3 = _____

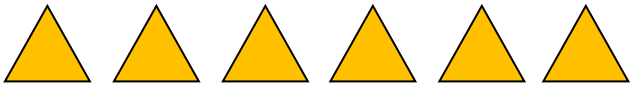

Total: _____

6 - 5 = _____

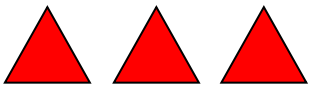

Total: _____

3 - 1 = _____

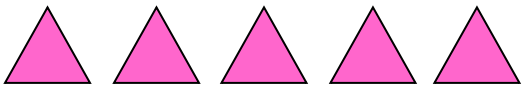

Total: _____

5 - 2 = _____

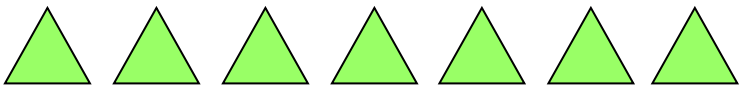

Total: _____

7 - 6 = _____

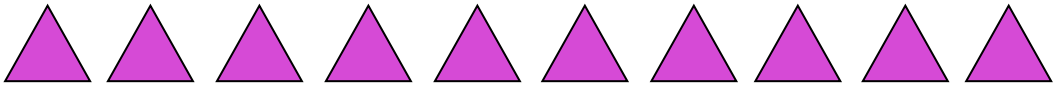

Total: _____

10 - 4 = _____

© www.k5learning.com

Answers

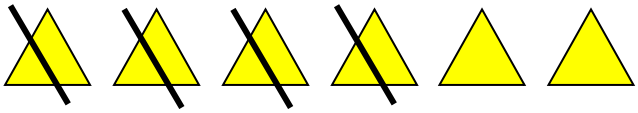 6 - 4 = 2	Total: 6
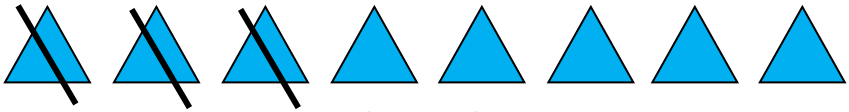 8 - 3 = 5	Total: 8
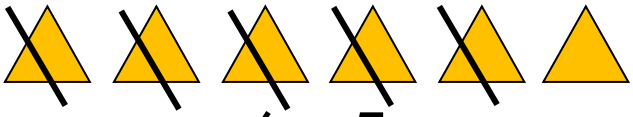 6 - 5 = 1	Total: 6
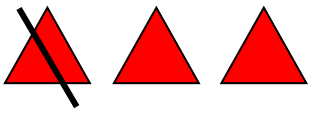 3 - 1 = 2	Total: 3
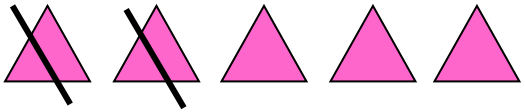 5 - 2 = 3	Total: 9
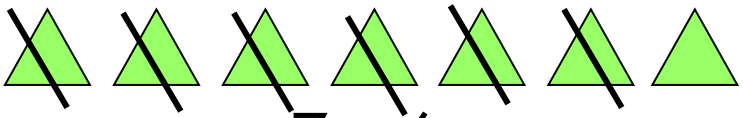 7 - 6 = 1	Total: 7
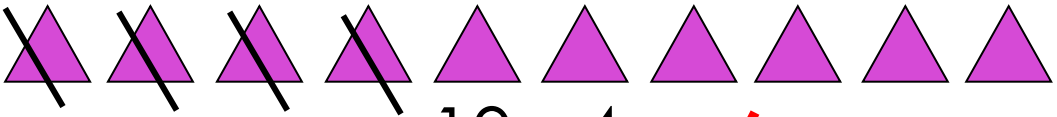 10 - 4 = 6	Total: 10

© www.k5learning.com