Subtraction sentences

Grade 1 Subtraction Worksheet

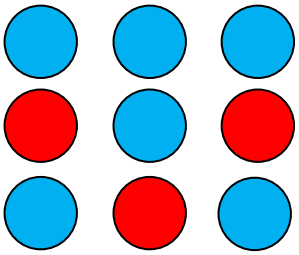

There are 9 balls. Circle the equation that describes how many balls are blue. Write the answer.

9 -

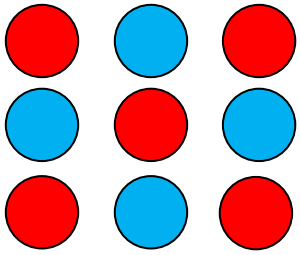

2 = __ 9 - 3 = __

9 - 4 = __ 6 - 3 = __

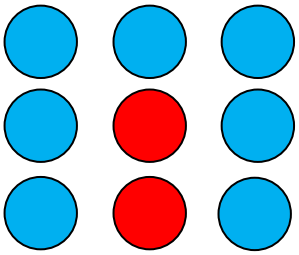

4 + 5 = __ 5 - 4 = __

9 - 5 = __ 5 - 9 = __

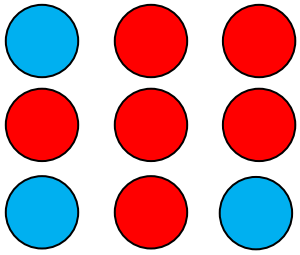

9 + 2 = __ 7 - 2 = __

7 + 2 = __ 9 - 2 = __

9 -

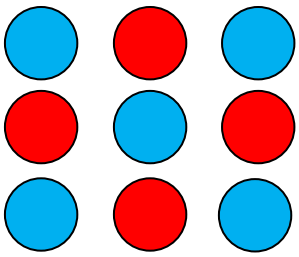

3 = __ 9 - 6 = __

8 - 3 = __ 8 - 6 = __

8 -

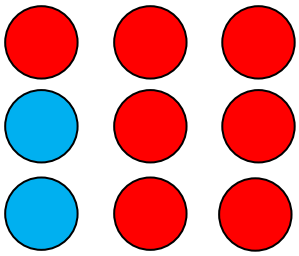

4 = __ 8 + 4 = __

9 - 4 = __ 9 + 4 = __

9 - 7 = __ 9 - 2 = __

8 - 4 = __ 8 - 7 = __

© www.k5learning.com

Answers

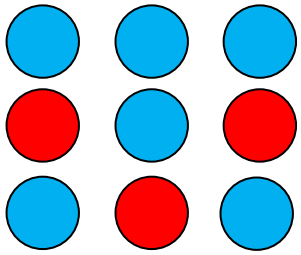

9 -

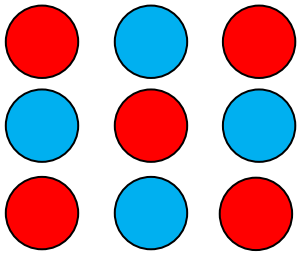

2 = __ 9 - 3 = **6**

9 - 4 = __ 6 - 3 =

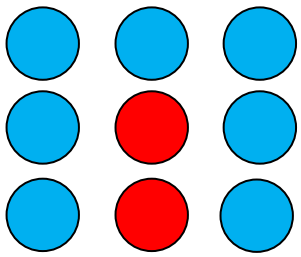

4 + 5 = __ 5 - 4 = __

9 - 5 = **4** 5 - 9 = __

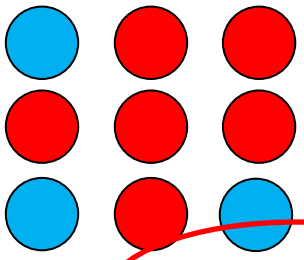

9 + 2 = __ 7 - 2 = __

7 + 2 = __ 9 - 2 = **7**

9 -

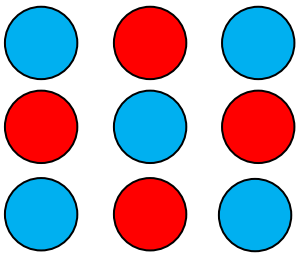

3 = __ 9 - 6 = **3**

8 - 3 = __ 8 - 6 =

8 -

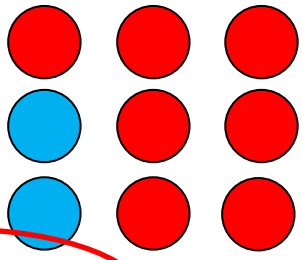

4 = __ 8 + 4 = __

9 - 4 = **5** 9 + 4 = __

9 - 7 = **2** 9 - 2 = __

8 8 - 7 = __

© www.k5learning.com