Measuring lengths using a ruler

Grade 1 Measurement Worksheet

Measure the following objects using the ruler provided.

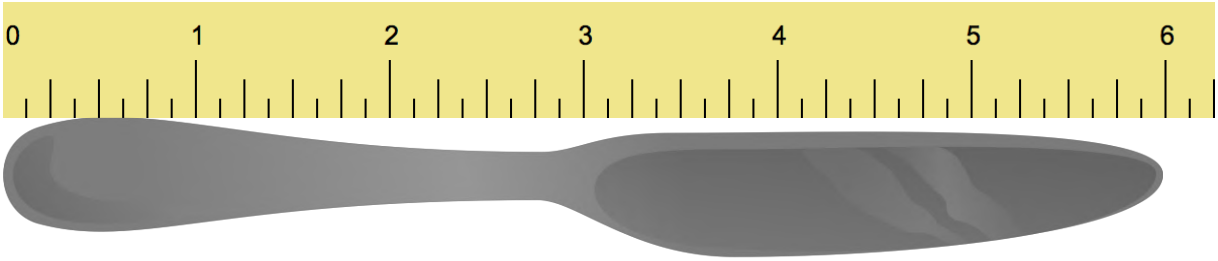

Length: _____ inches

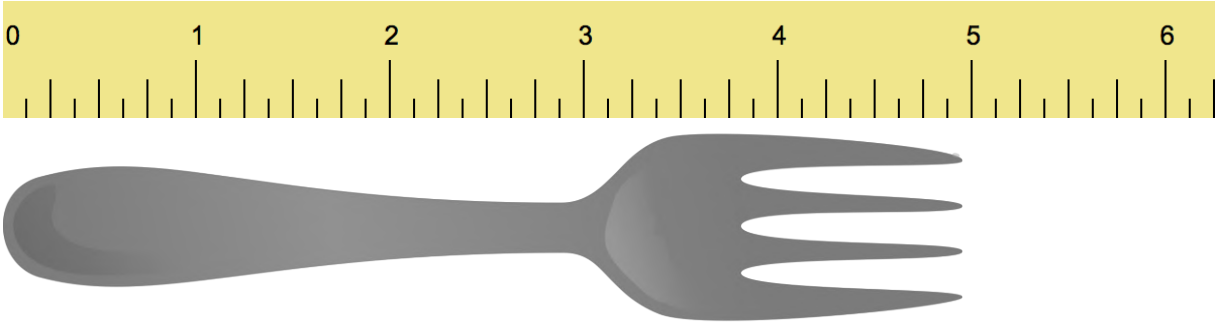

Length: _____ inches

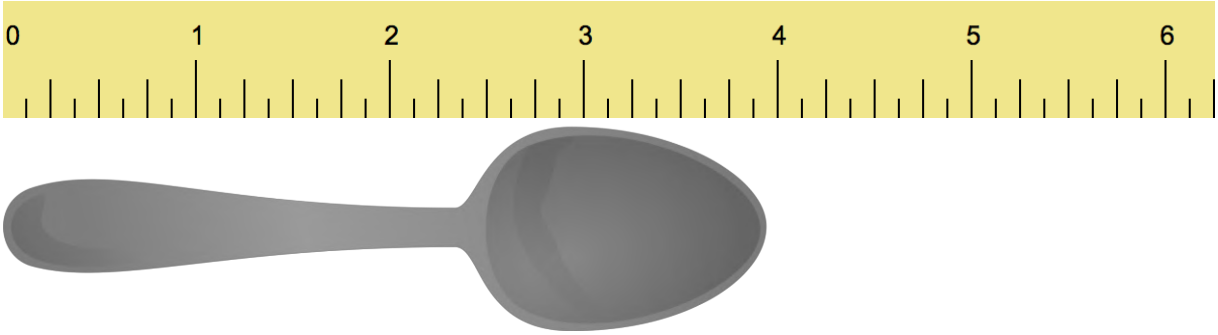

Length: _____ inches

© www.k5learning.com

Answers

Knife:	6 inches
Fork:	5 inches
Spoon:	4 inches