Measuring lengths in centimeters using a ruler

Grade 1 Measurement Worksheet

Measure the following objects using the ruler provided.

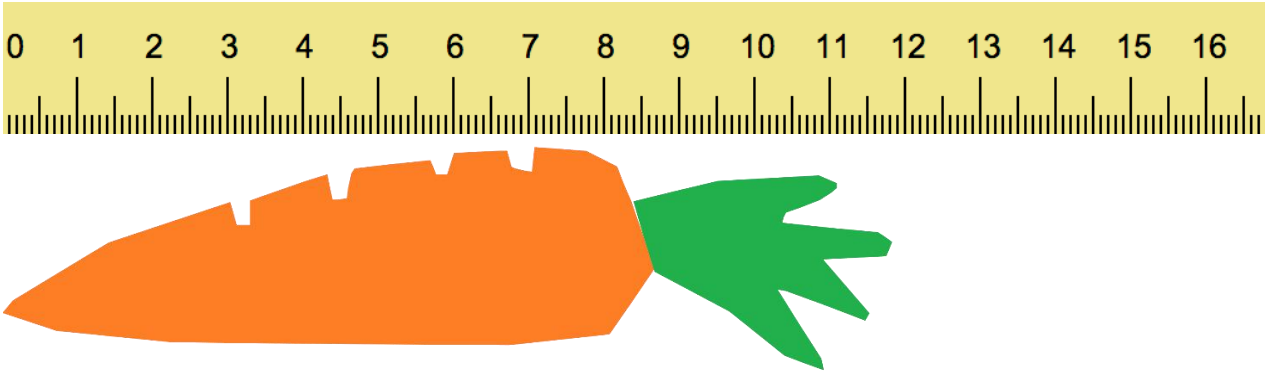

Length: _____ centimeters

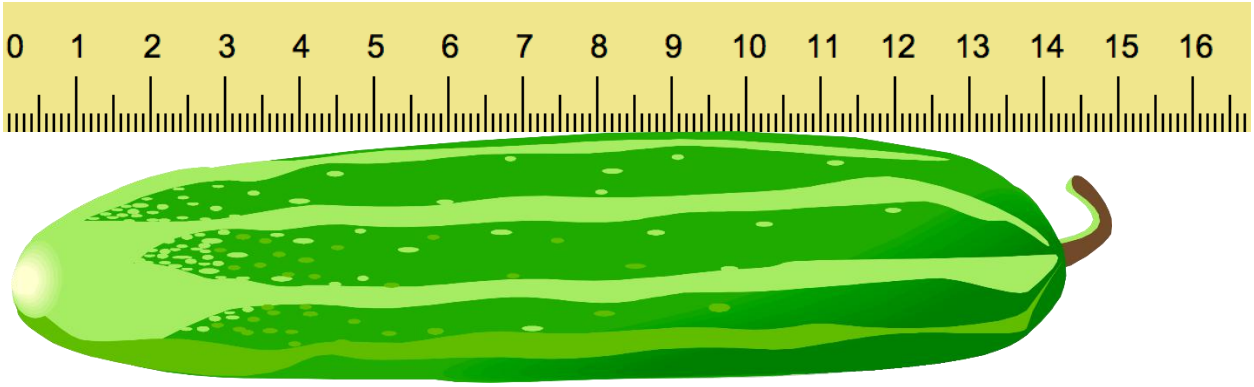

Length: _____ centimeters

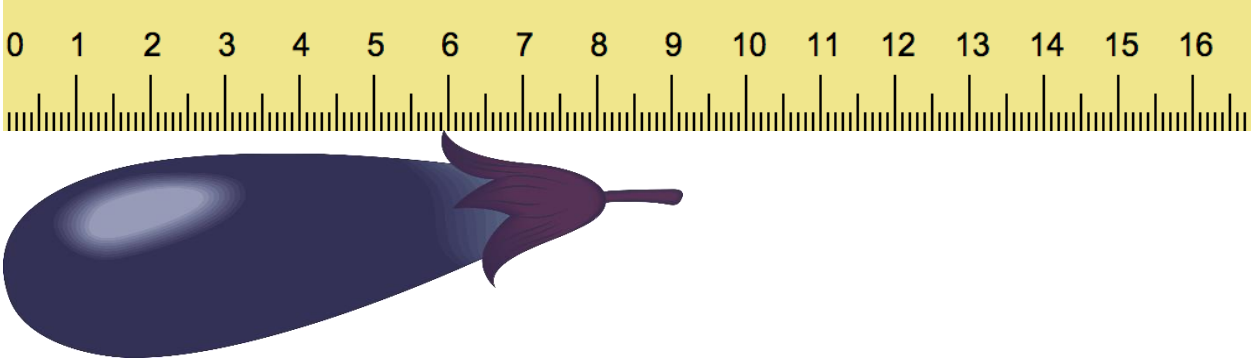

Length: _____ centimeters

Answers

Carrot: 12 centimeters
Cucumber: 15 centimeters
Eggplant: 9 centimeters