Comparing the weight of two objects

Grade 1 Measurement Worksheet

Circle the objects that weigh more.

Postcard	Guitar	Scissors	Closet

Tie	Christmas Tree	Cake	Key

Circle the objects that weigh less.

Headphone	Bathtub	Vitamins	Letter

Fish	Whale	Apple	Peanut

© www.k5learning.com

Answers

Circle the objects that weigh more.

Postcard	Guitar
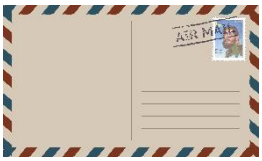	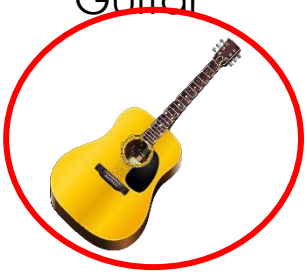

Scissors	Closet
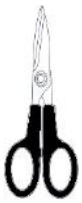	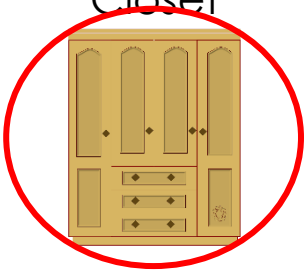

Tie	Christmas Tree
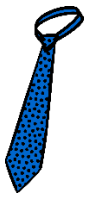	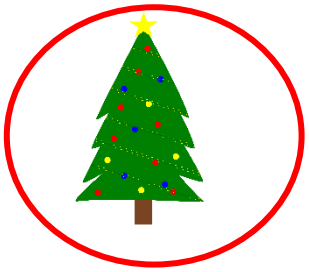

Cake	Key
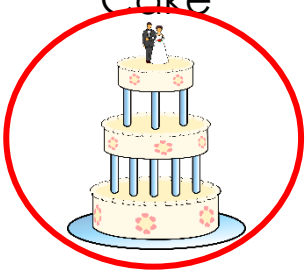	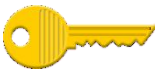

Circle the objects that weigh less.

Headphone	Bathtub
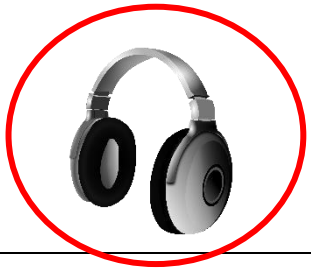	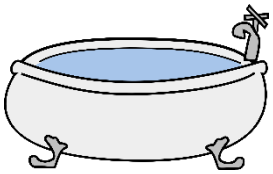

Vitamins	Letter
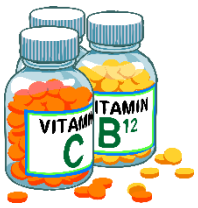	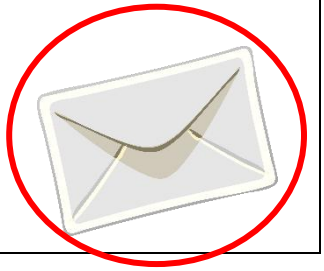

Fish	Whale
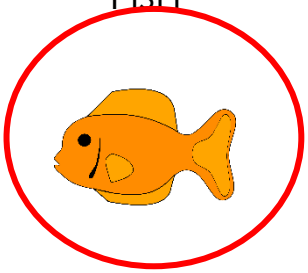	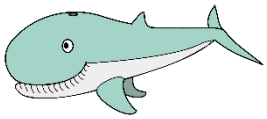

Apple	Peanut
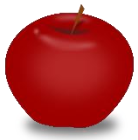	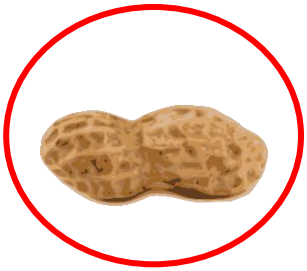

© www.k5learning.com