# Longer / Shorter

Grade 1 Measurement Worksheet

Look at the pictures in the boxes. Answer the question by circling the correct picture.

| Which is longer? | Which is shorter? |
| --- | --- |
| | |
| **Which has shorter ears?** | **Which has longer legs?** |
| | |
| **Which has a longer tail?** | **Which has a longer neck?** |
| | |


© www.k5learning.com

## Answers

| Which is longer? | Which is shorter? |
| --- | --- |
| 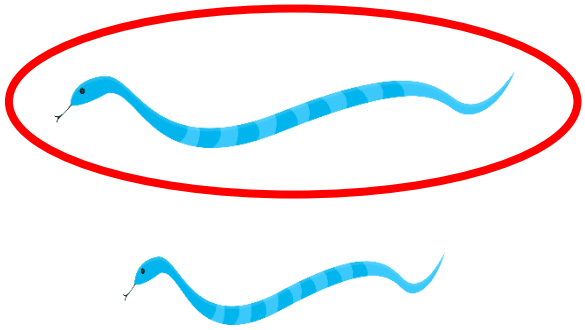 | 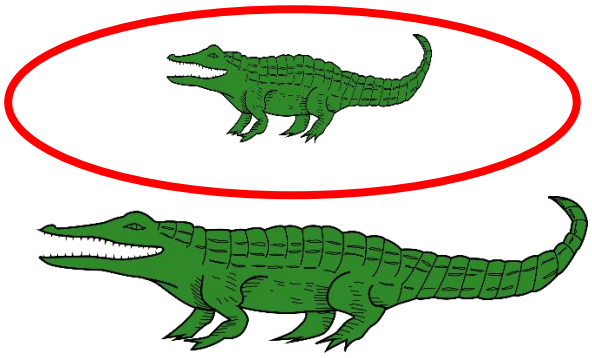 |
| **Which has shorter ears?** | **Which has longer legs?** |
| 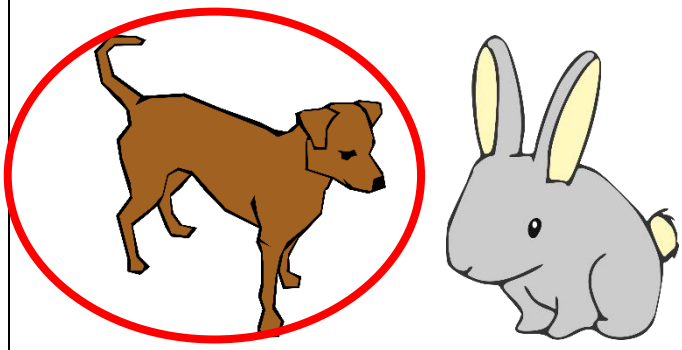 | 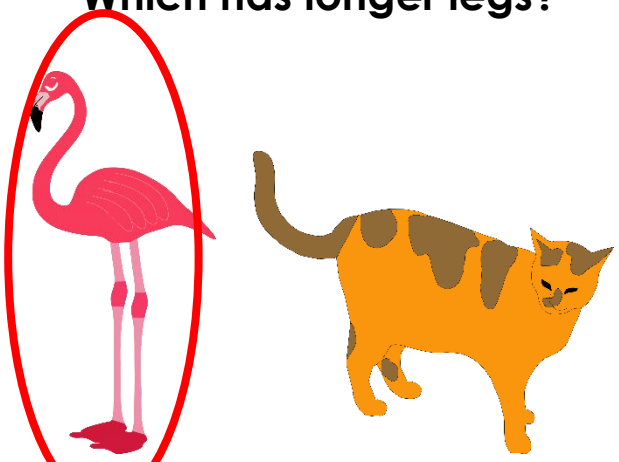 |
| **Which has a longer tail?** | **Which has a longer neck?** |
| 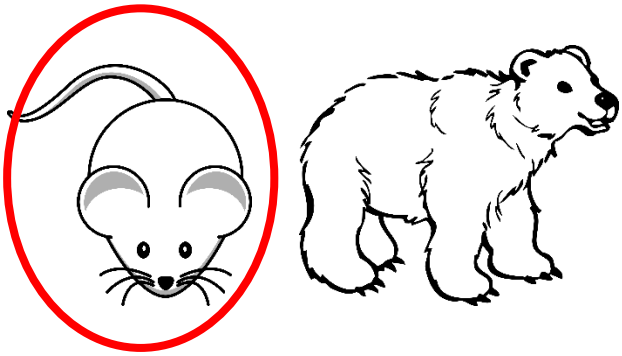 | 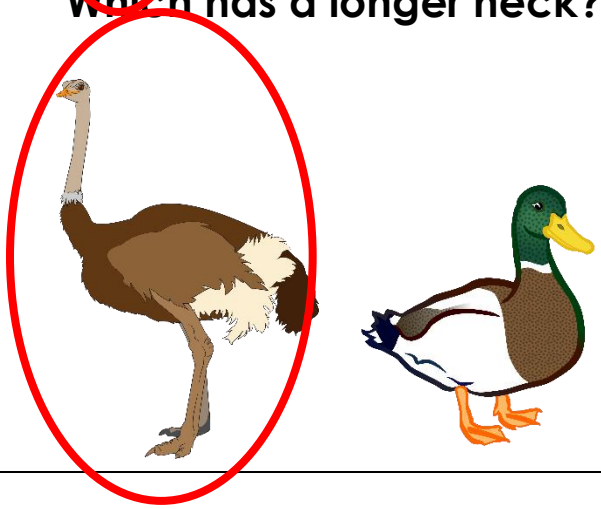 |


© www.k5learning.com