Comparing lengths using centimeters

Grade 1 Measurement Worksheet

Measure the following objects and circle the shorter object.

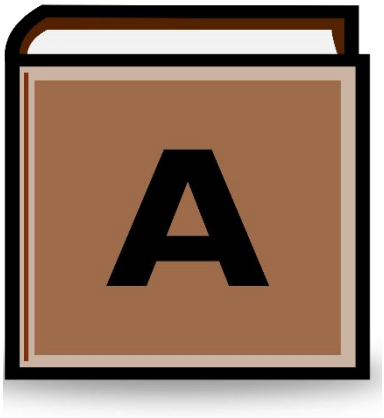

Length: _____ centimeters

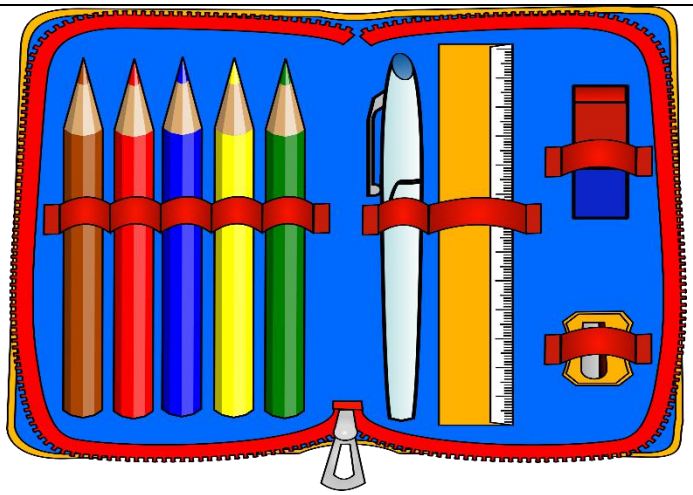

Length: _____ centimeters

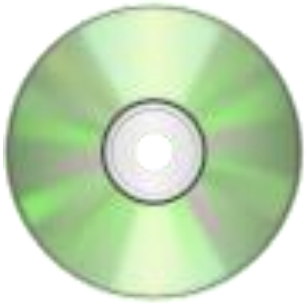

Length: _____ centimeters

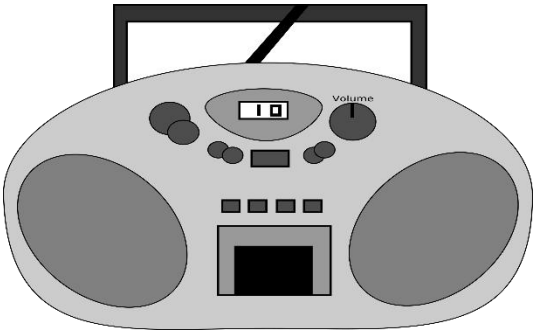

Length: _____ centimeters

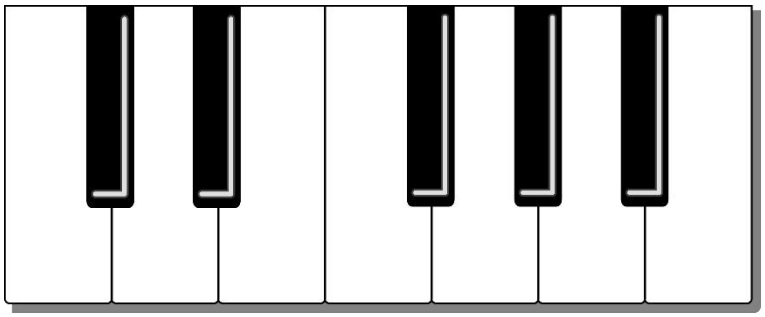

Length: _____ centimeters

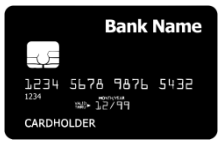

Length: _____ centimeters

© www.k5learning.com

Answers

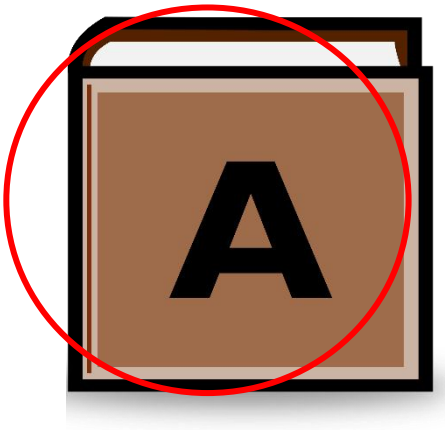

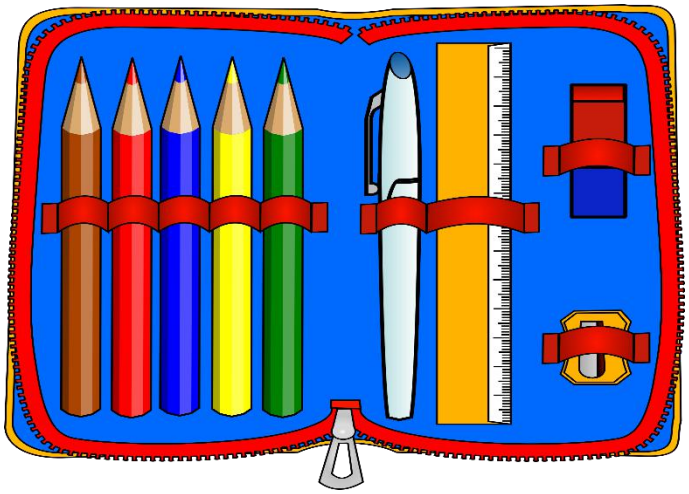

Length: 5 centimeters Length: 9 centimeters

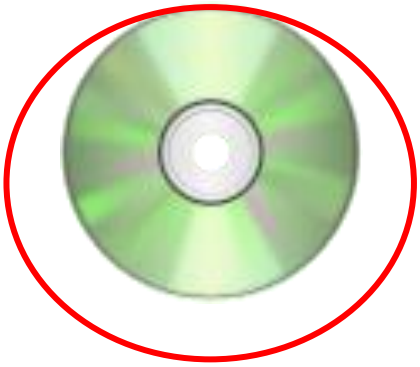

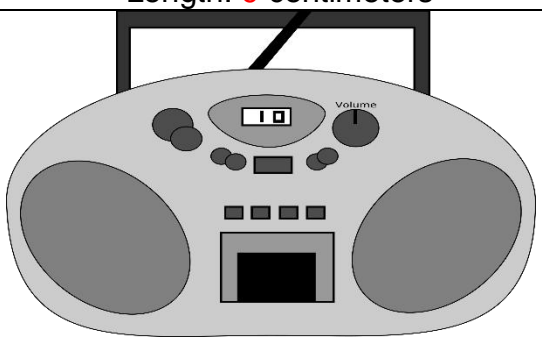

Length: 4 centimeters Length: 7 centimeters

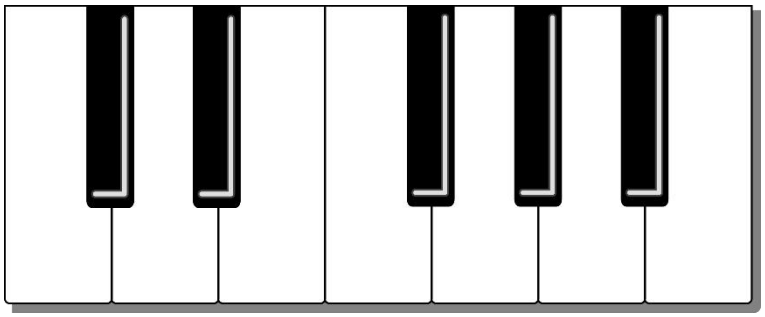

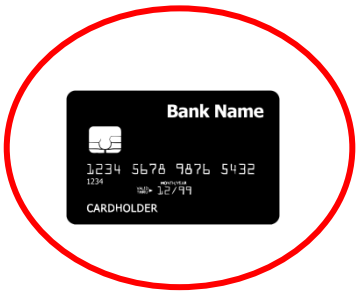

Length: 10 centimeters Length: 3 centimeters