Plant life cycle

Grade 1 Science Worksheet

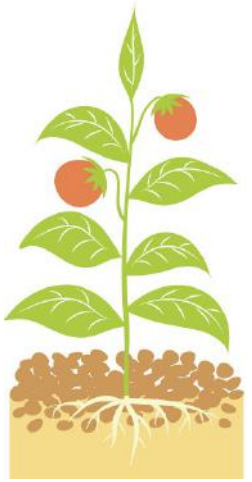

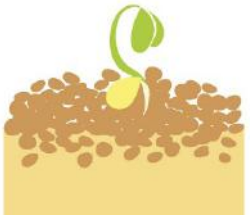

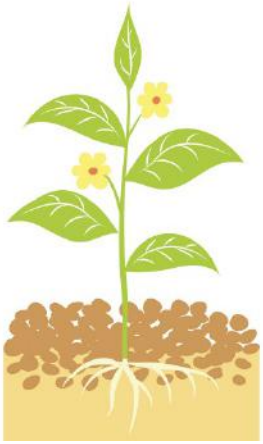

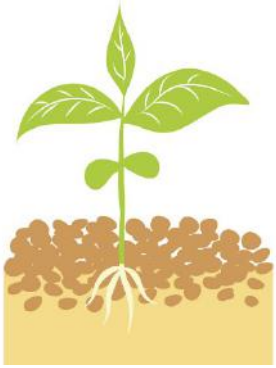

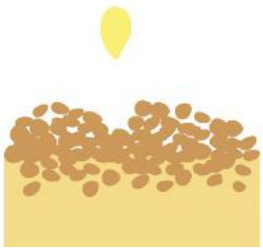

Write numbers 1 to 5 to show the correct order of the plant's life cycle. Label each step.

sprout seed fruit flower plant

© www.k5learning.com

Answers

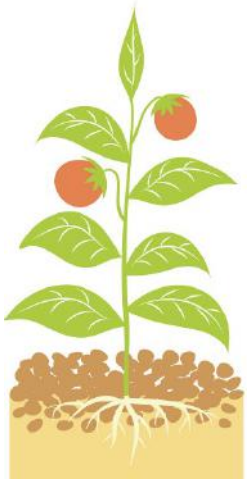

fruit

5

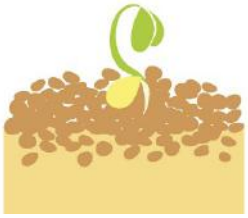

sprout

2

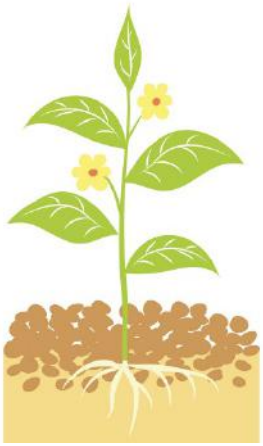

flower

4

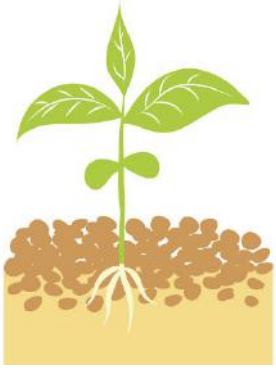

plant

3

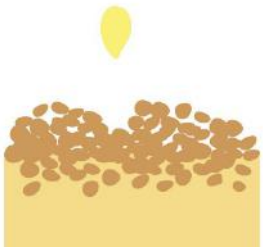

seed

1

© www.k5learning.com