Identifying right angles

Grade 3 Geometry Worksheet

Mark and count the number of right angles in the following figures.

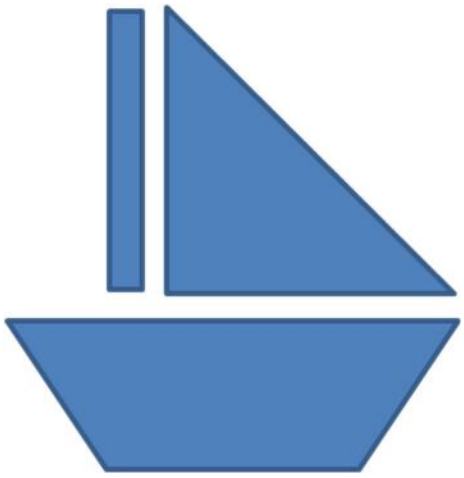

_____ right angle(s)

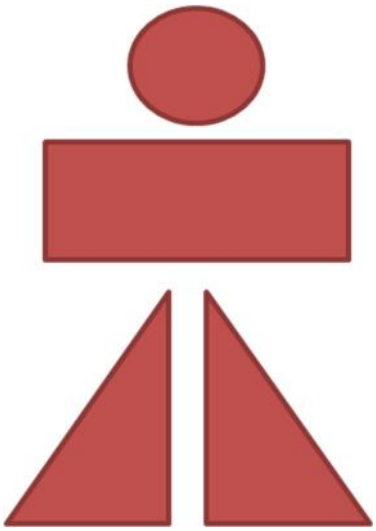

_____ right angle(s)

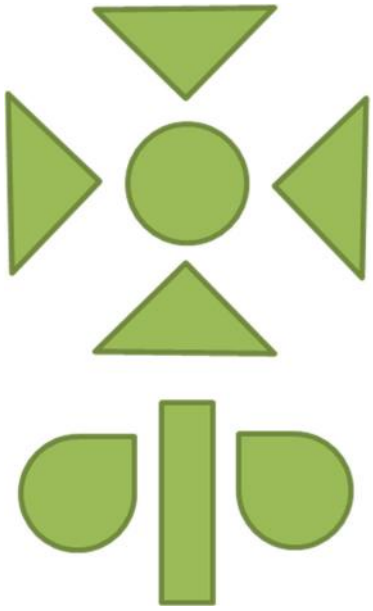

_____ right angle(s)

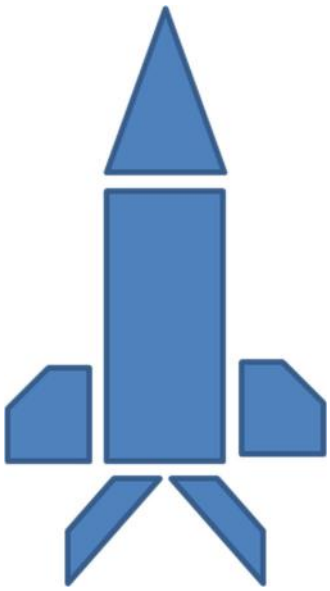

_____ right angle(s)

© www.k5learning.com

Answers

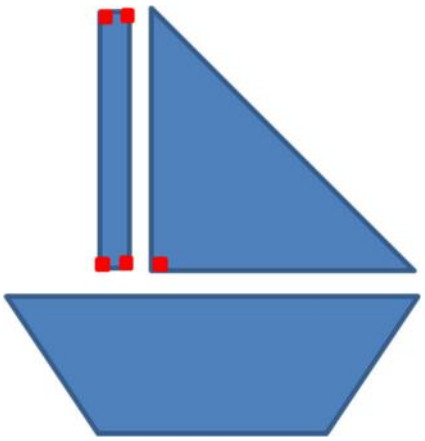 **5** right angle(s)	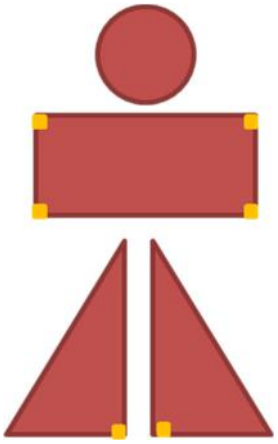 **6** right angle(s)
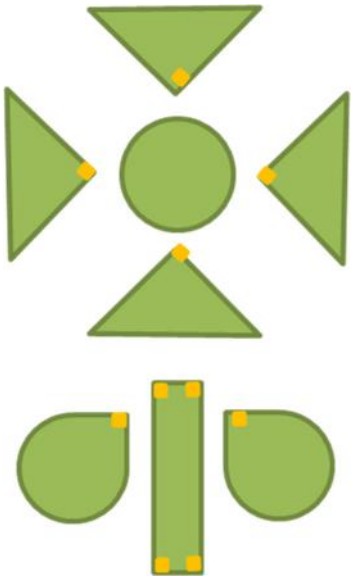 **10** right angle(s)	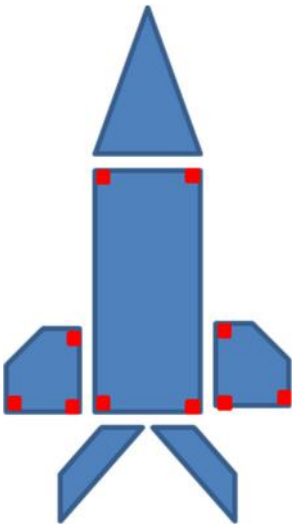 **10** right angle(s)

© www.k5learning.com