Lines of symmetry

Grade 3 Geometry Worksheet

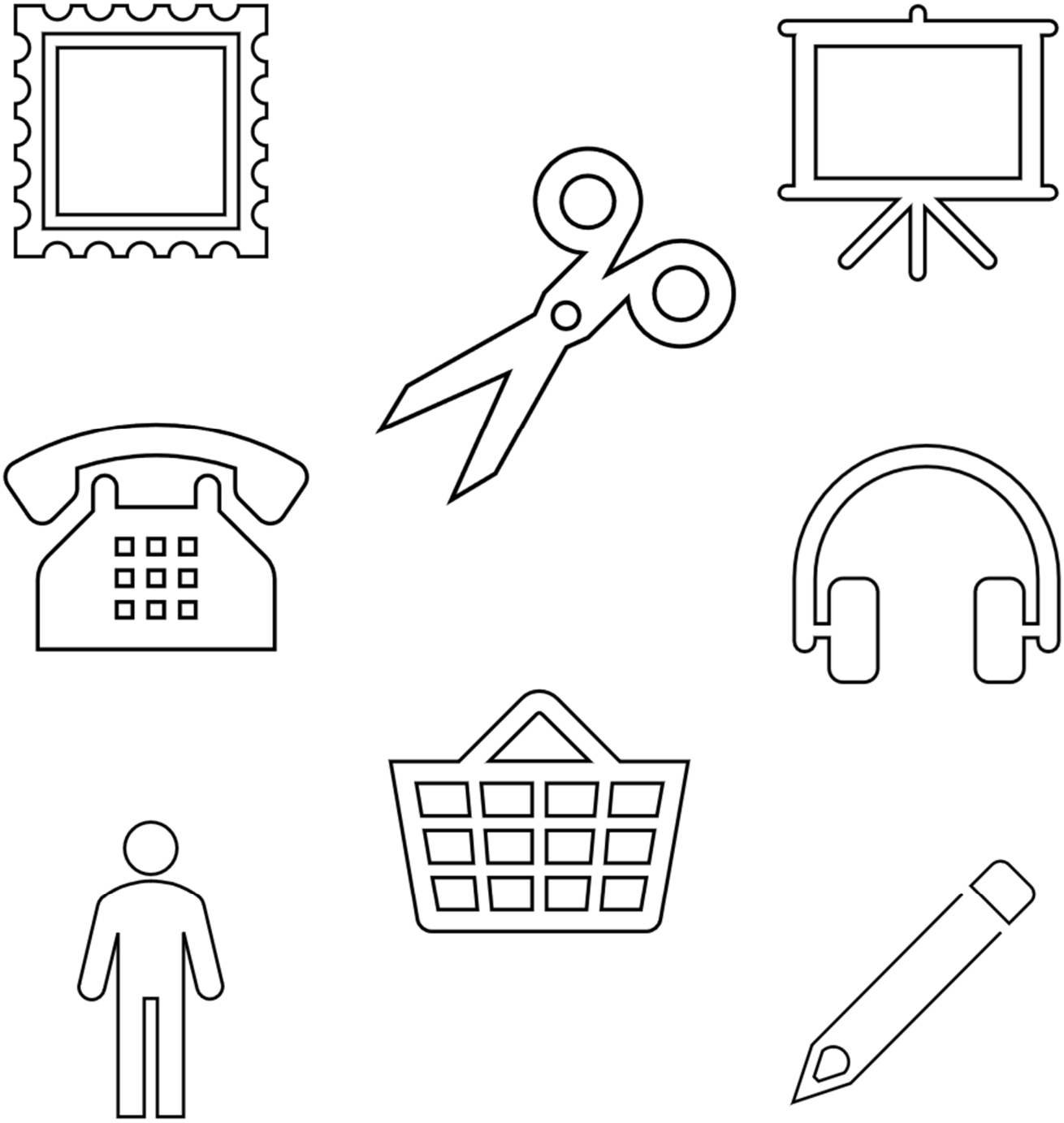

Draw the line of symmetry which cuts the following shapes in half.
Hint: Some shapes can be cut in more than one way.

© www.k5learning.com

Answers

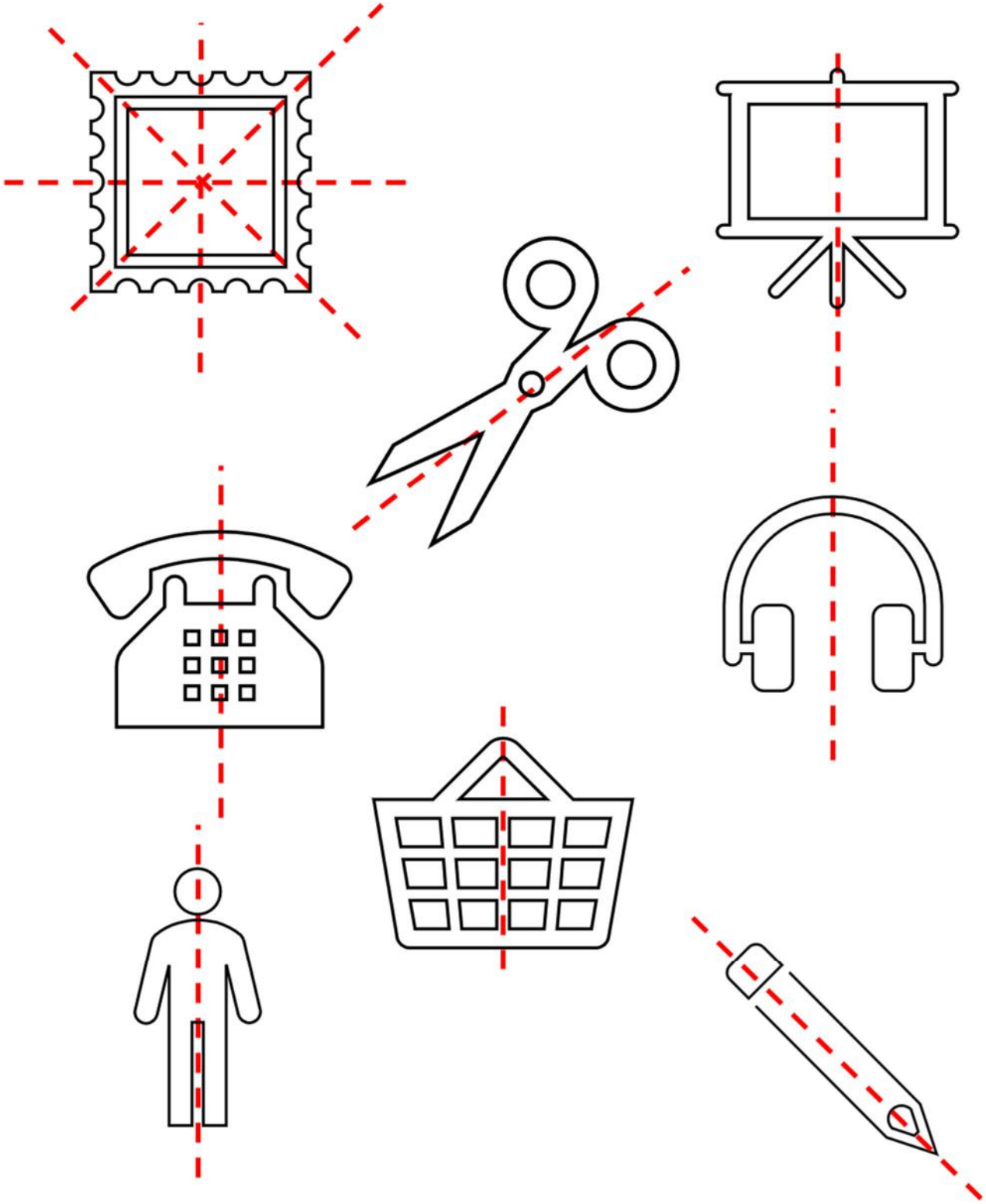

© www.k5learning.com