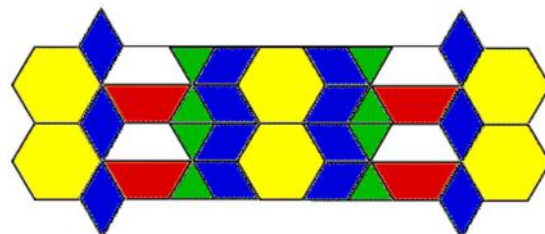


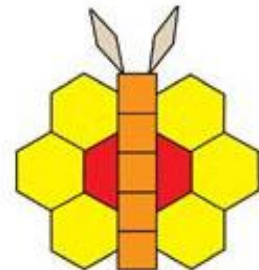

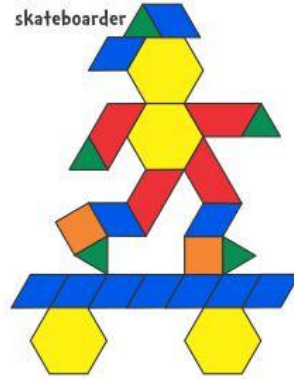



Lines of symmetry

Grade 3 Geometry Worksheet

Draw the line(s) of symmetry on each shape. If a shape has no lines of symmetry, draw an X through it.



Answers

