Elapsed time - forward and backwards (5 minute increments)

Grade 3 Time Worksheet

Draw the clock hands to show the time it was or will be.

1.

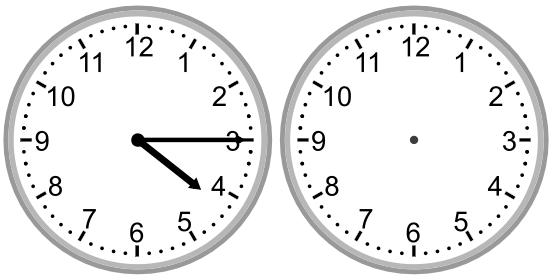

What time will it be in 2 hours?

2.

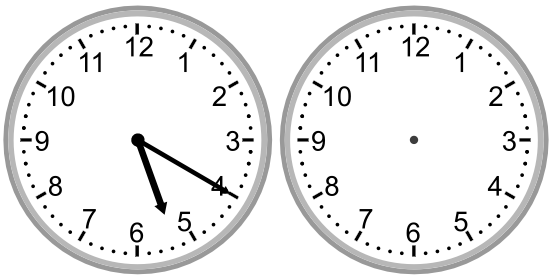

What time will it be in 2 hours 25 minutes?

3.

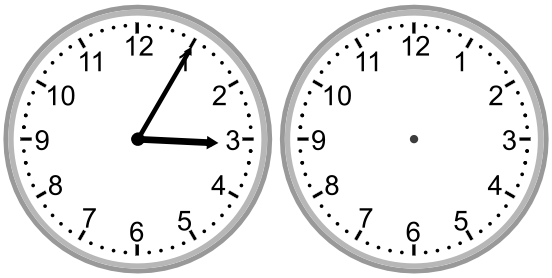

What time will it be in 2 hours 20 minutes?

4.

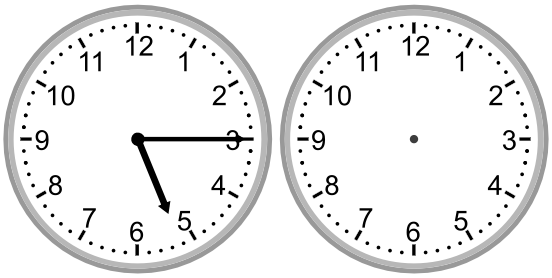

What time will it be in 4 hours 20 minutes?

5.

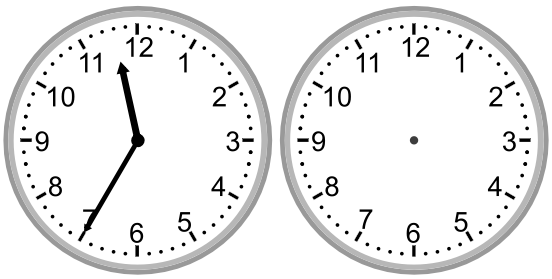

What time will it be in 2 hours 15 minutes?

6.

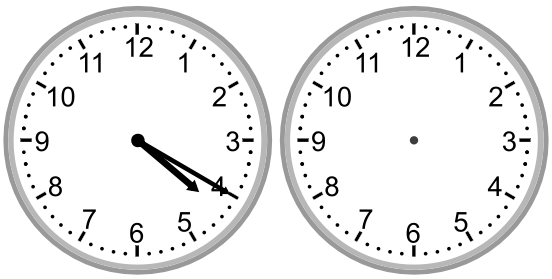

What time will it be in 4 hours 10 minutes?

© www.k5learning.com

Elapsed time - forward and backwards (5 minute increments)

Grade 3 Time Worksheet

Answers:

1.

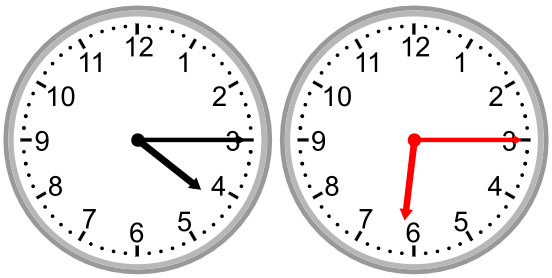

What time will it be in 2 hours?

2.

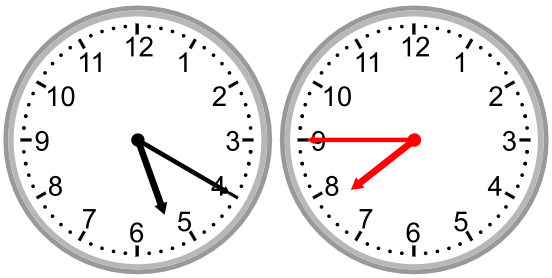

What time will it be in 2 hours 25 minutes?

3.

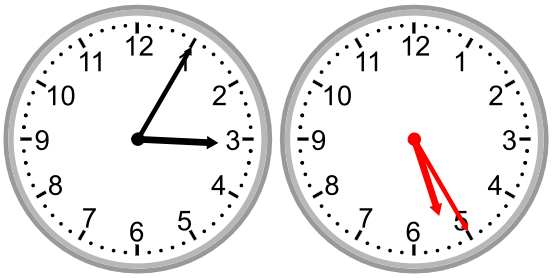

What time will it be in 2 hours 20 minutes?

4.

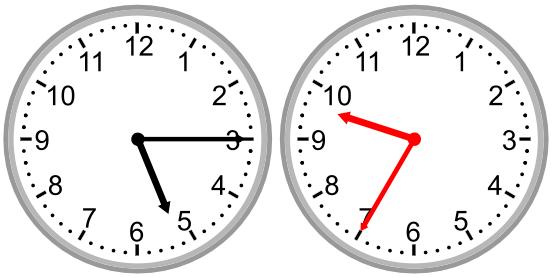

What time will it be in 4 hours 20 minutes?

5.

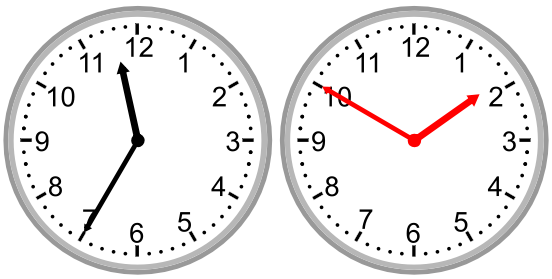

What time will it be in 2 hours 15 minutes?

6.

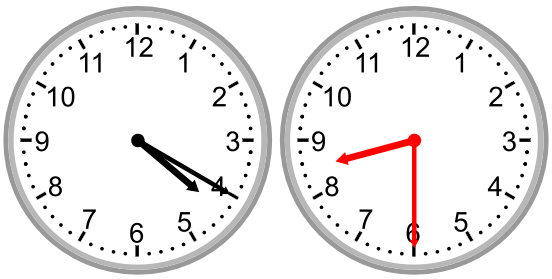

What time will it be in 4 hours 10 minutes?

© www.k5learning.com