# Comparing proper fractions

Grade 3 Fractions Worksheet

Write > (greater than), < (less than) or = (equal to) between the fractions.

1)

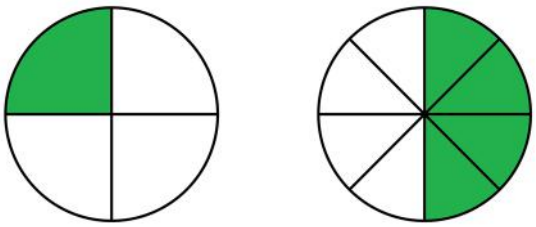

$\frac{1}{4}$ ☐ $\frac{4}{8}$

2)

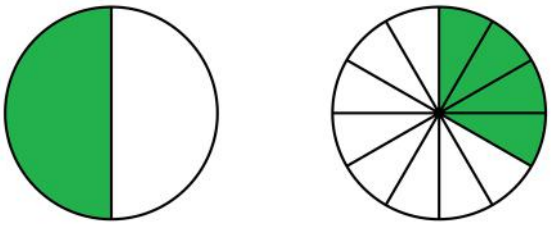

$\frac{1}{2}$ ☐ $\frac{4}{12}$

3)

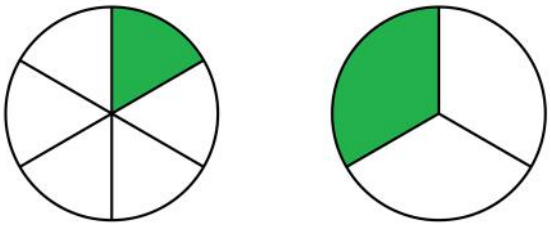

$\frac{1}{6}$ ☐ $\frac{1}{3}$

4)

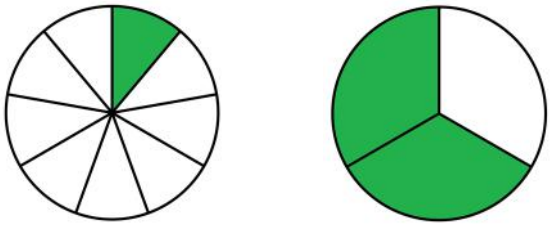

$\frac{1}{9}$ ☐ $\frac{2}{3}$

5)

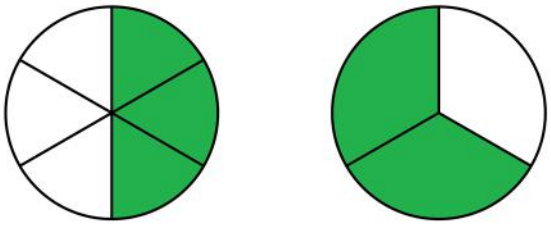

$\frac{3}{6}$ ☐ $\frac{2}{3}$

6)

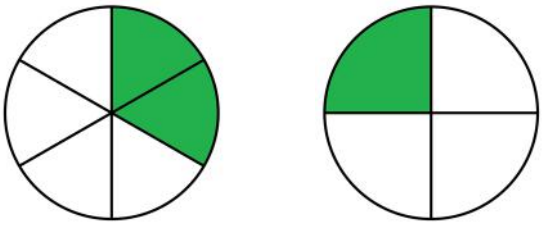

$\frac{2}{6}$ ☐ $\frac{1}{4}$

7)

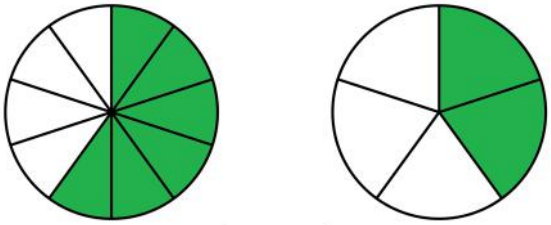

$\frac{6}{10}$ ☐ $\frac{2}{5}$

8)

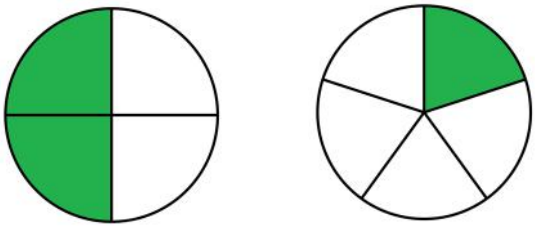

$\frac{2}{4}$ ☐ $\frac{1}{5}$


© www.k5learning.com

# Answers

1)

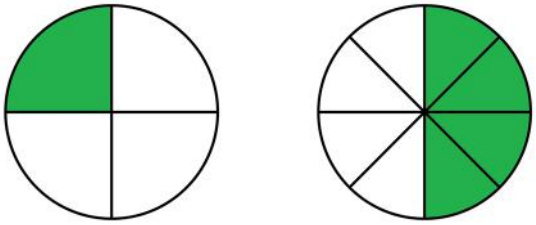

$\frac{1}{4}$ < $\frac{4}{8}$

2)

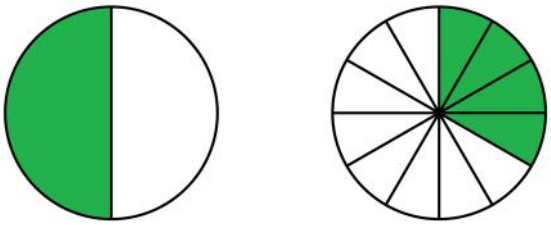

$\frac{1}{2}$ > $\frac{4}{12}$

3)

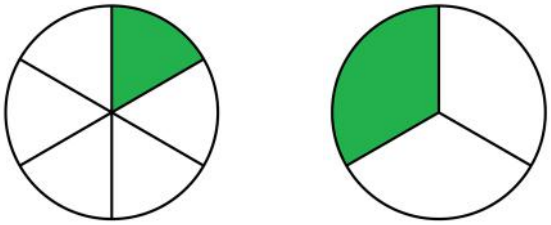

$\frac{1}{6}$ < $\frac{1}{3}$

4)

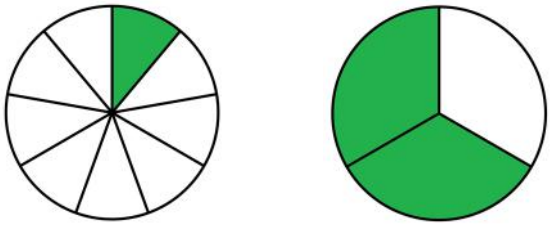

$\frac{1}{9}$ < $\frac{2}{3}$

5)

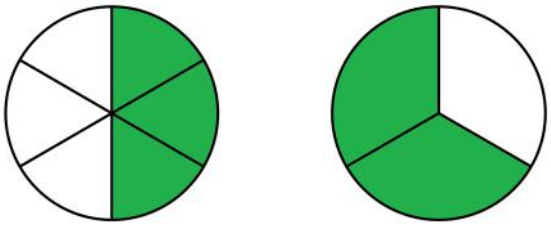

$\frac{3}{6}$ < $\frac{2}{3}$

6)

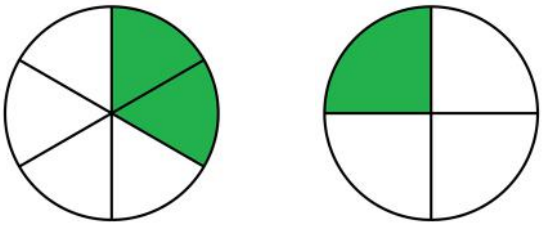

$\frac{2}{6}$ > $\frac{1}{4}$

7)

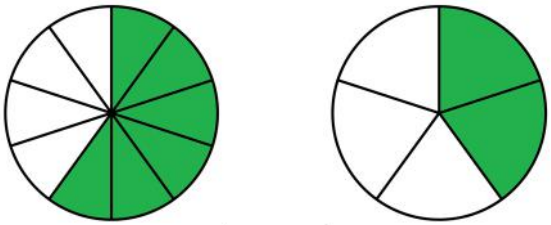

$\frac{6}{10}$ > $\frac{2}{5}$

8)

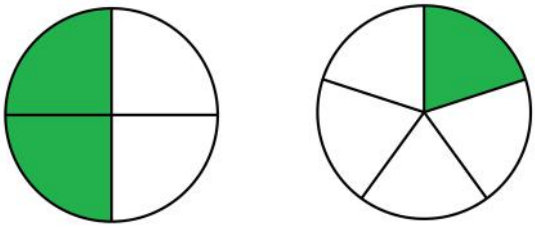

$\frac{2}{4}$ > $\frac{1}{5}$


© www.k5learning.com