# Comparing fractions with same denominator

Grade 3 Fractions Worksheet

Write > (greater than), < (less than) or = (equal to) between the fractions.

1)

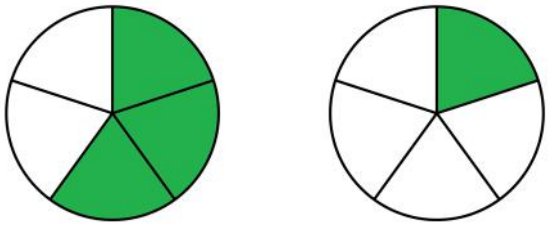

$\frac{3}{5}$ ☐ $\frac{1}{5}$

2)

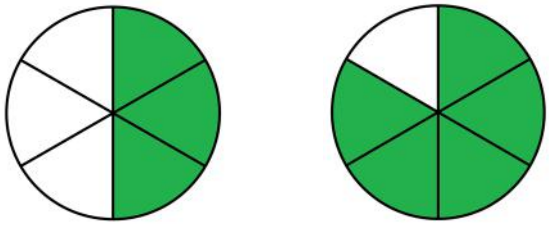

$\frac{3}{6}$ ☐ $\frac{5}{6}$

3)

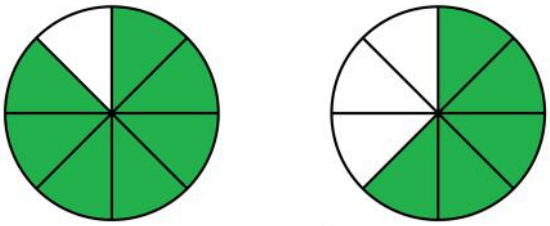

$\frac{7}{8}$ ☐ $\frac{5}{8}$

4)

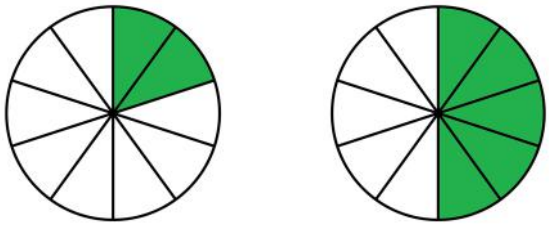

$\frac{2}{10}$ ☐ $\frac{5}{10}$

5)

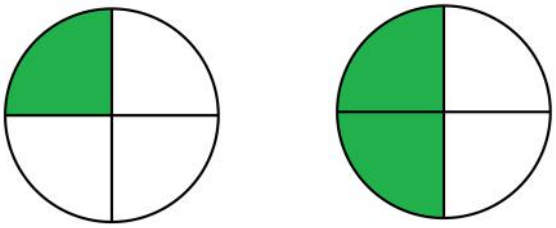

$\frac{1}{4}$ ☐ $\frac{2}{4}$

6)

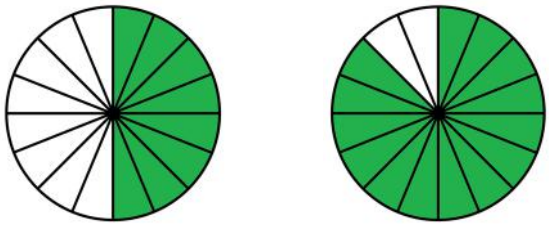

$\frac{8}{16}$ ☐ $\frac{14}{16}$

7)

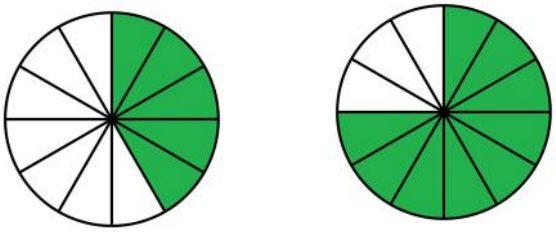

$\frac{5}{12}$ ☐ $\frac{9}{12}$

8)

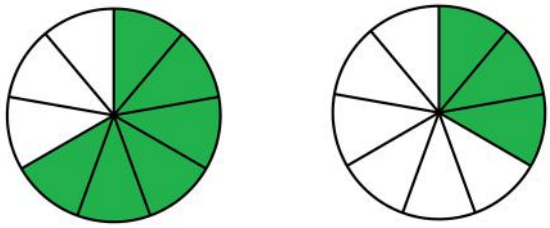

$\frac{6}{9}$ ☐ $\frac{3}{9}$


© www.k5learning.com

# Answers

1)

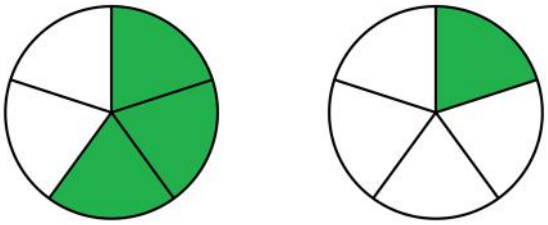

$\frac{3}{5}$ > $\frac{1}{5}$

2)

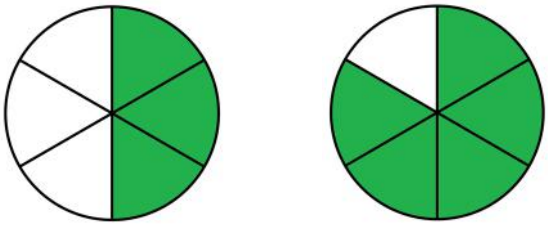

$\frac{3}{6}$ < $\frac{5}{6}$

3)

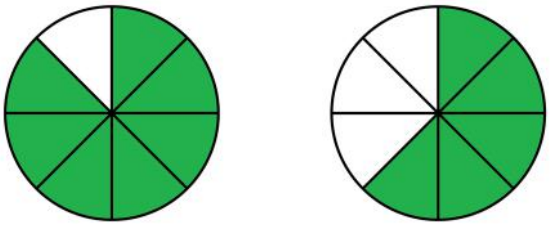

$\frac{7}{8}$ > $\frac{5}{8}$

4)

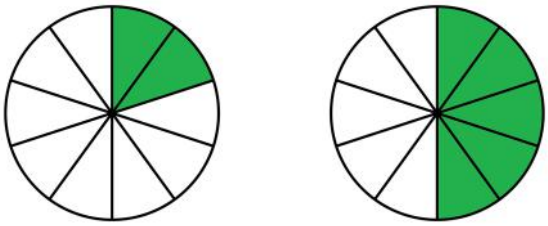

$\frac{2}{10}$ < $\frac{5}{10}$

5)

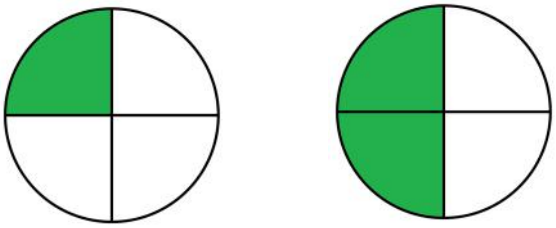

$\frac{1}{4}$ < $\frac{2}{4}$

6)

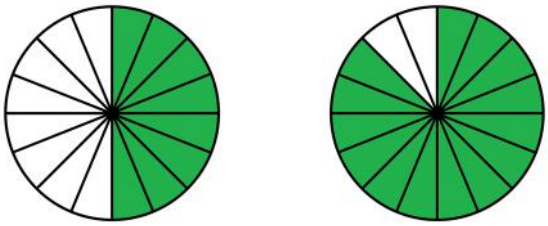

$\frac{8}{16}$ < $\frac{14}{16}$

7)

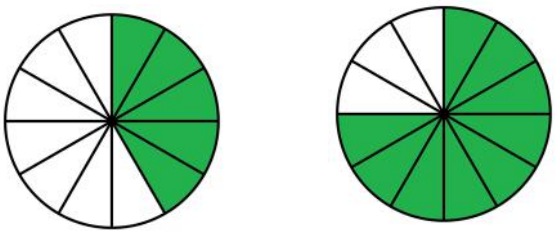

$\frac{5}{12}$ < $\frac{9}{12}$

8)

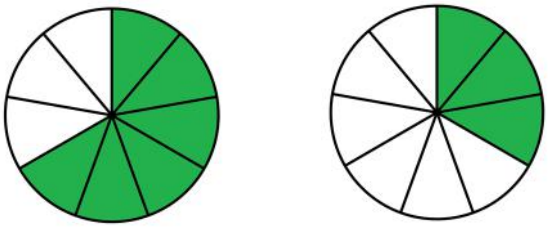

$\frac{6}{9}$ > $\frac{3}{9}$


© www.k5learning.com