Elapsed time - forwards and backwards (whole hours)

Grade 2 Time Worksheet

Draw the clock hands to show the time it was or will be.

1.

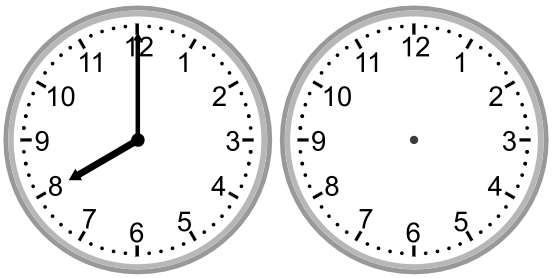

What time will it be in 2 hours?

2.

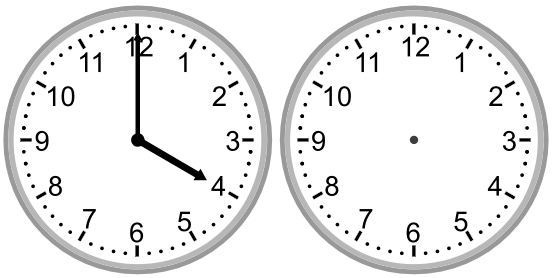

What time was it 5 hours ago?

3.

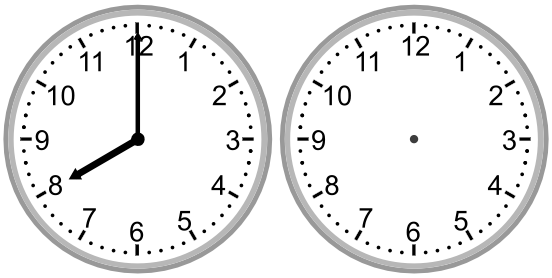

What time was it 4 hours ago?

4.

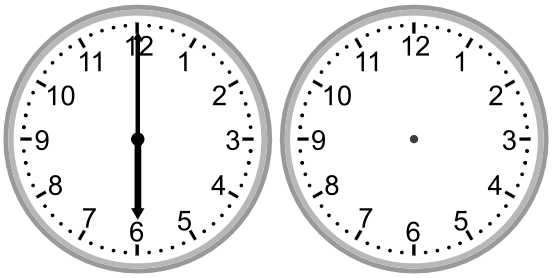

What time will it be in 1 hour?

5.

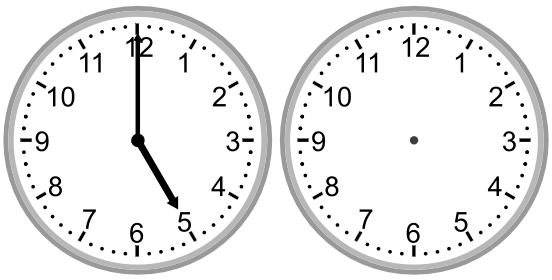

What time was it 4 hours ago?

6.

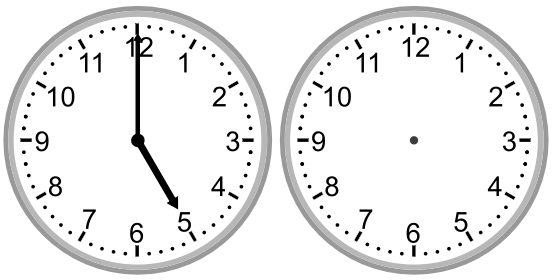

What time will it be in 3 hours?

© www.k5learning.com

Elapsed time - forwards and backwards (whole hours)

Grade 2 Time Worksheet

Answers:

1.

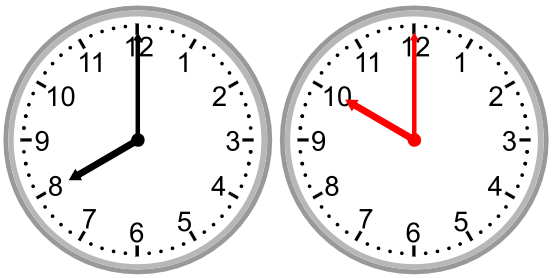

What time will it be in 2 hours?

2.

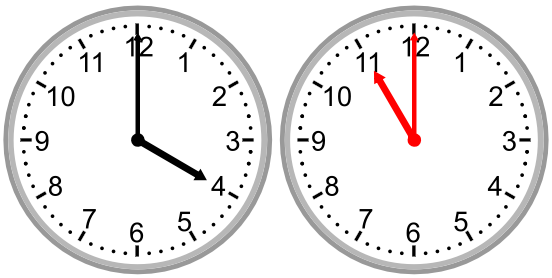

What time was it 5 hours ago?

3.

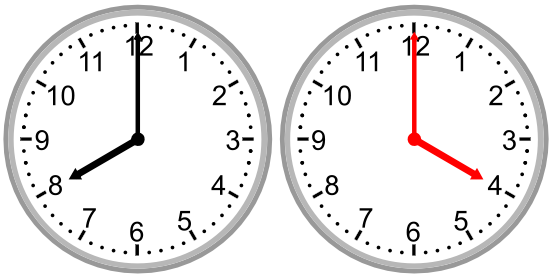

What time was it 4 hours ago?

4.

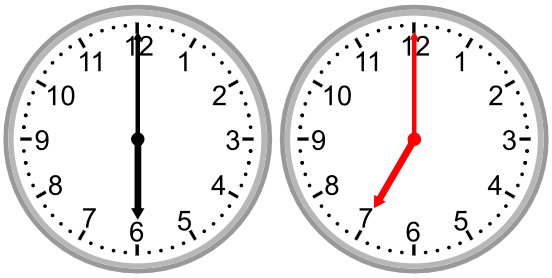

What time will it be in 1 hour?

5.

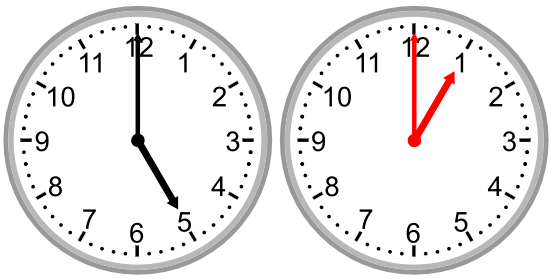

What time was it 4 hours ago?

6.

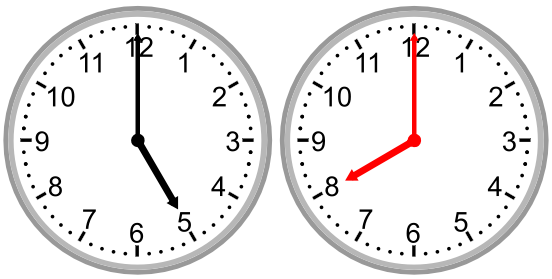

What time will it be in 3 hours?

© www.k5learning.com