# Telling time - whole hours

## Grade 2 Time Worksheet

Write the time below each clock.

1. 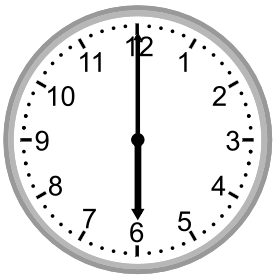

2. 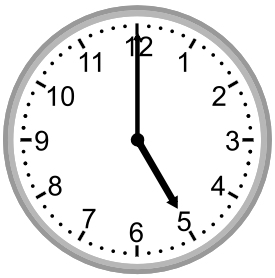

3. 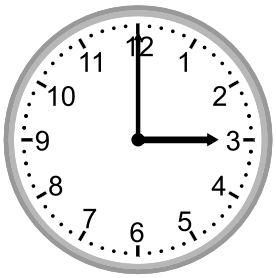

4. 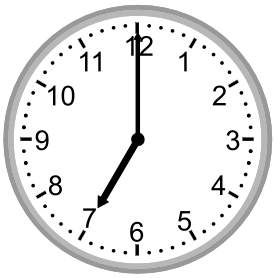

5. 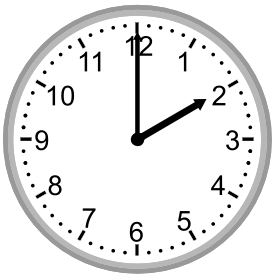

6. 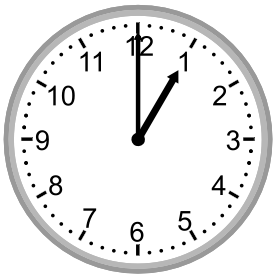

7. 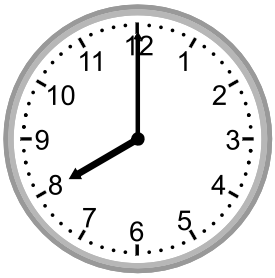

8. 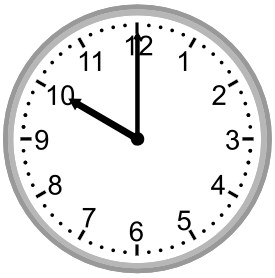

9. 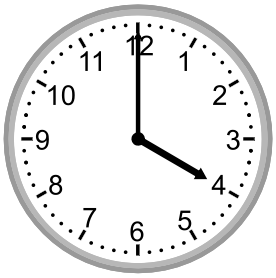


© www.k5learning.com

# Telling time - whole hours

## Grade 2 Time Worksheet

Write the time below each clock.

1. 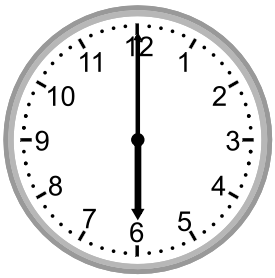

6:00

2. 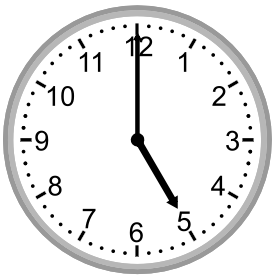

5:00

3. 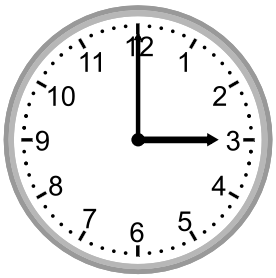

3:00

4. 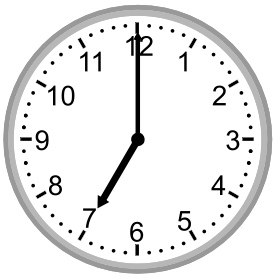

7:00

5. 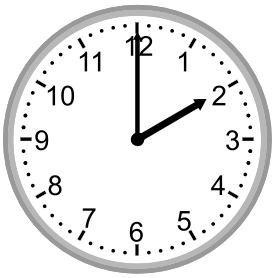

2:00

6. 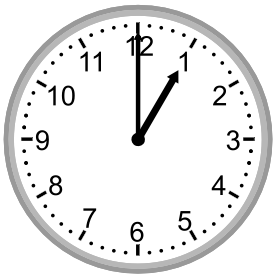

1:00

7. 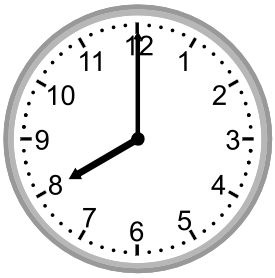

8:00

8. 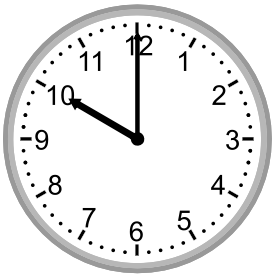

10:00

9. 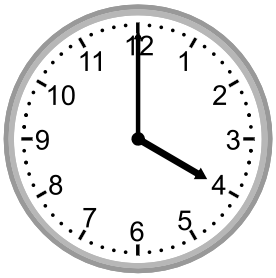

4:00


© www.k5learning.com