# Telling time - whole hours

## Grade 2 Time Worksheet

Write the time below each clock.

1. 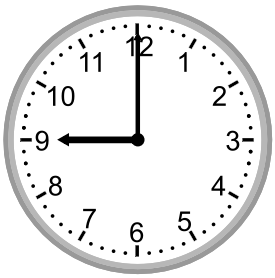

2. 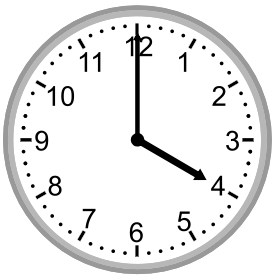

3. 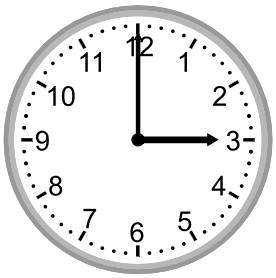

4. 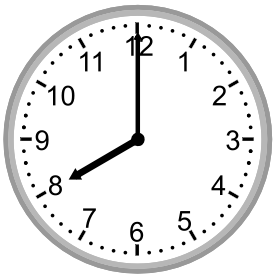

5. 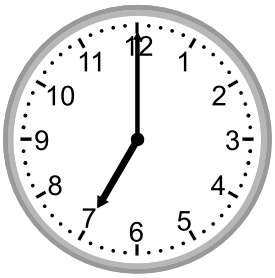

6. 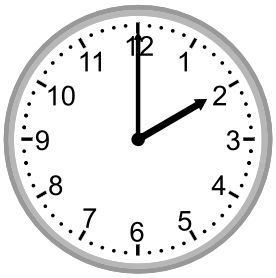

7. 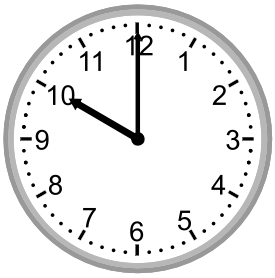

8. 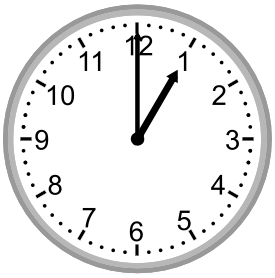

9. 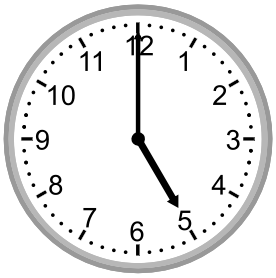


© www.k5learning.com

# Telling time - whole hours

## Grade 2 Time Worksheet

Write the time below each clock.

1.

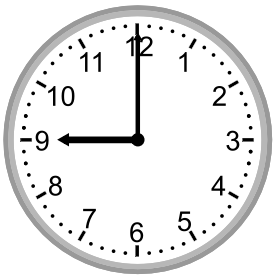

9:00

2.

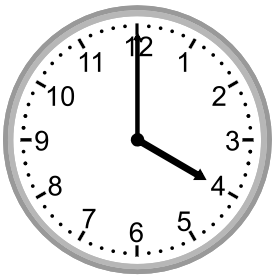

4:00

3.

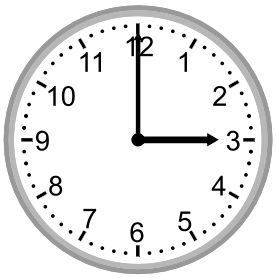

3:00

4.

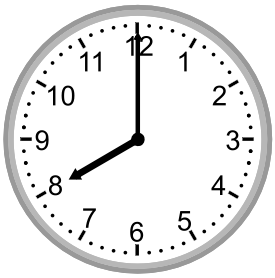

8:00

5.

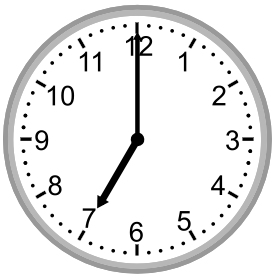

7:00

6.

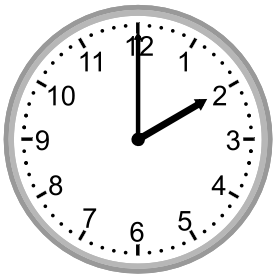

2:00

7.

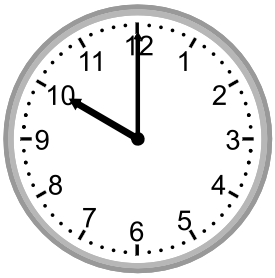

10:00

8.

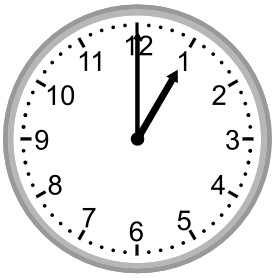

1:00

9.

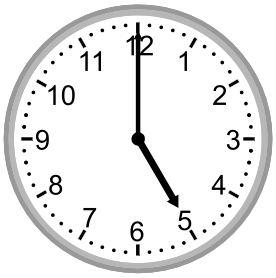

5:00


© www.k5learning.com