Telling time - half hours

Grade 2 Time Worksheet

Write the time below each clock.

1. 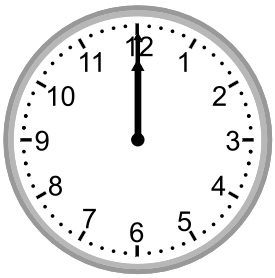

2. 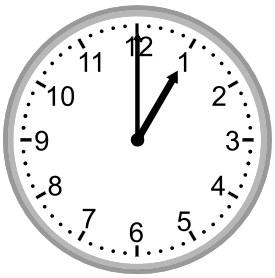

3. 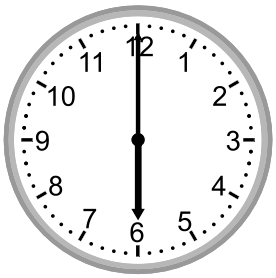

4. 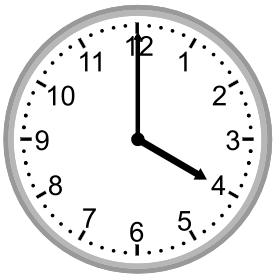

5. 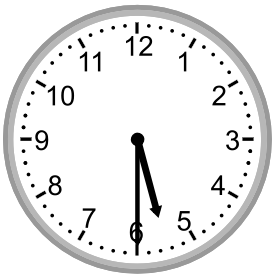

6. 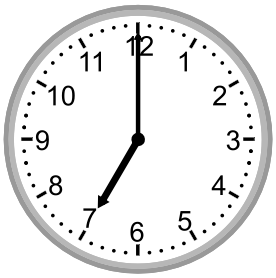

7. 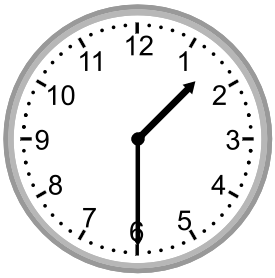

8. 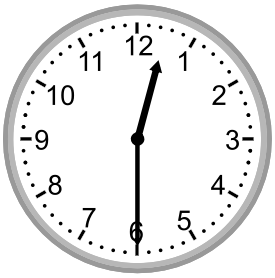

9. 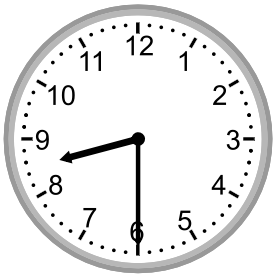

© www.k5learning.com

Telling time - half hours

Grade 2 Time Worksheet

Write the time below each clock.

1.

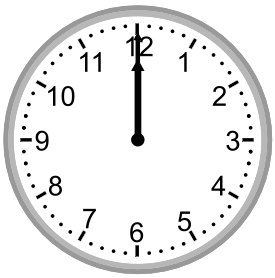

12:00

2.

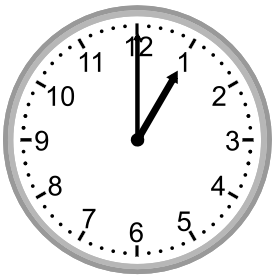

1:00

3.

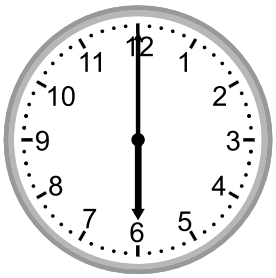

6:00

4.

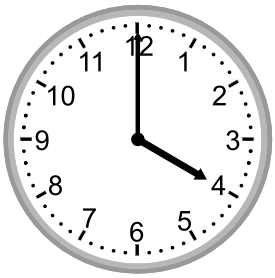

4:00

5.

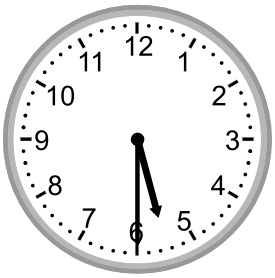

5:30

6.

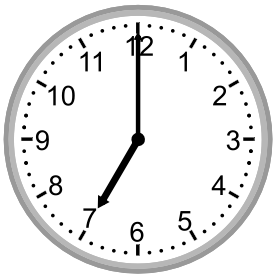

7:00

7.

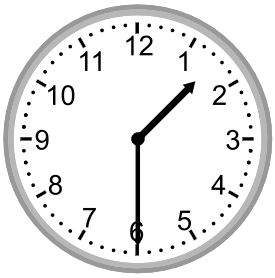

1:30

8.

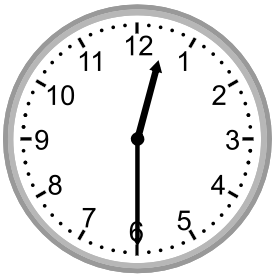

12:30

9.

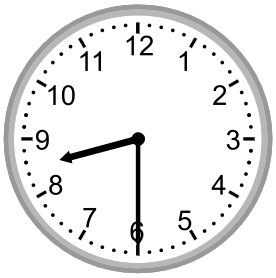

8:30

© www.k5learning.com