# Telling time - 5 minute intervals

## Grade 2 Time Worksheet

Write the time below each clock.

1.

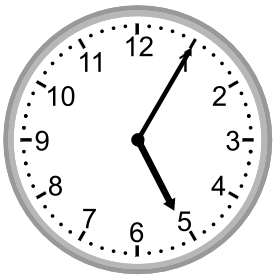

2.

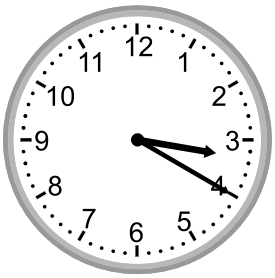

3.

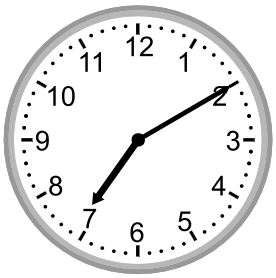

4.

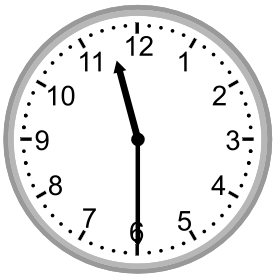

5.

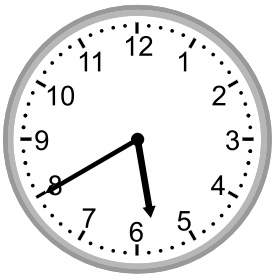

6.

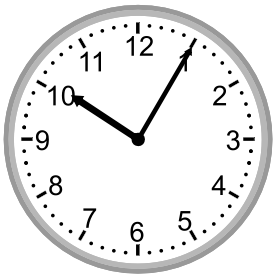

7.

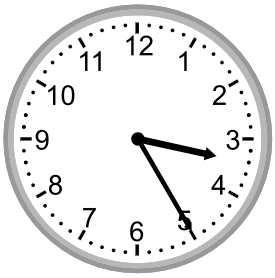

8.

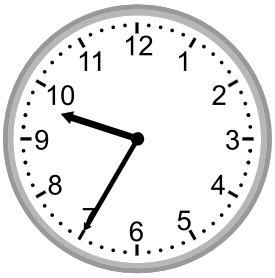

9.

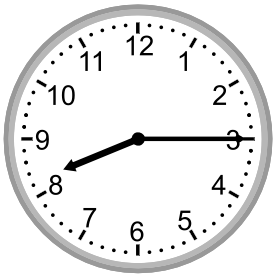


© www.k5learning.com

# Telling time - 5 minute intervals

## Grade 2 Time Worksheet

Write the time below each clock.

1.

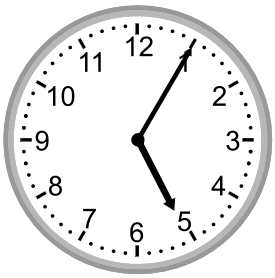

5:05

2.

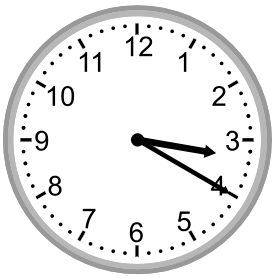

3:20

3.

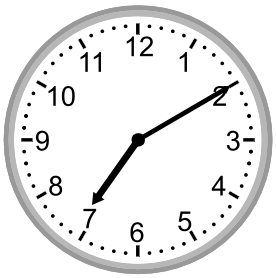

7:10

4.

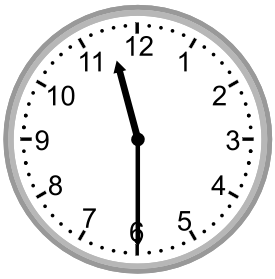

11:30

5.

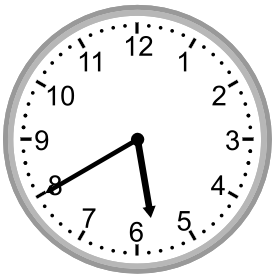

5:40

6.

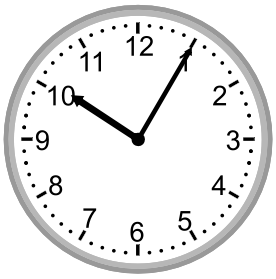

10:05

7.

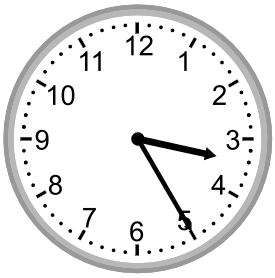

3:25

8.

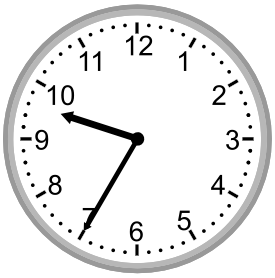

9:35

9.

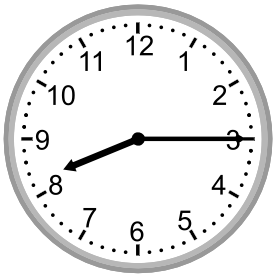

8:15


© www.k5learning.com