Telling time - 5 minute intervals

Grade 2 Time Worksheet

Write the time below each clock.

1.

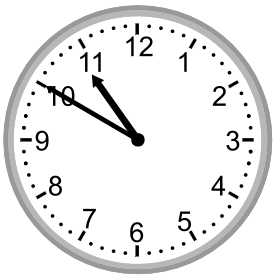

2.

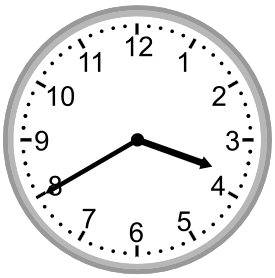

3.

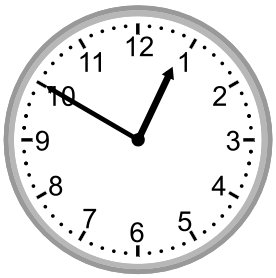

4.

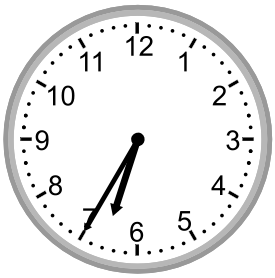

5.

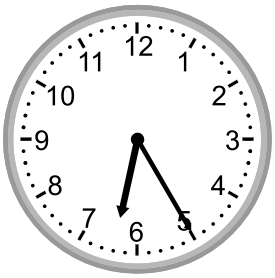

6.

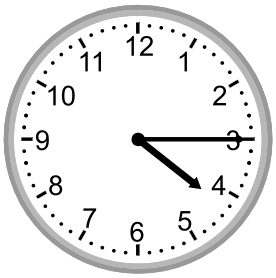

7.

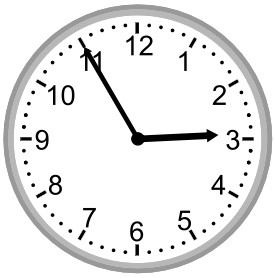

8.

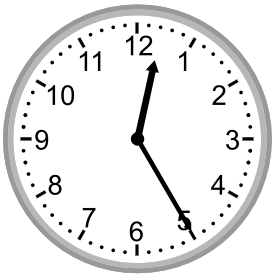

9.

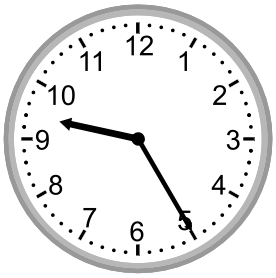

© www.k5learning.com

Telling time - 5 minute intervals

Grade 2 Time Worksheet

Write the time below each clock.

1.

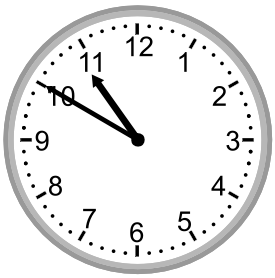

10:50

2.

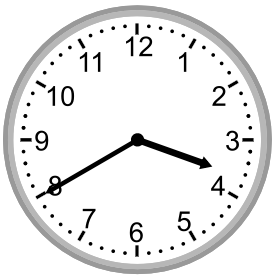

3:40

3.

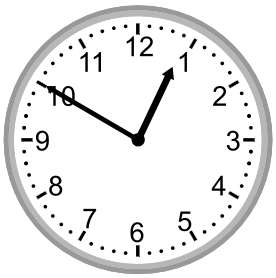

12:50

4.

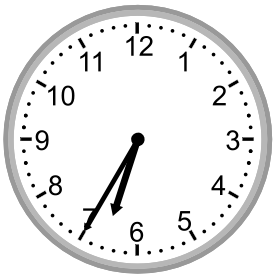

6:35

5.

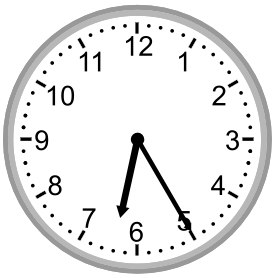

6:25

6.

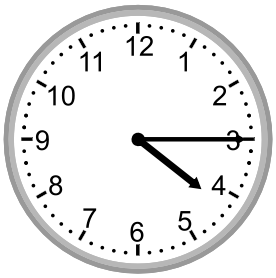

4:15

7.

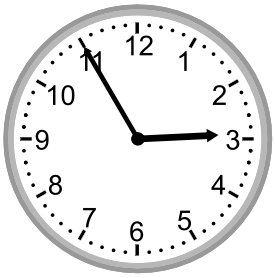

2:55

8.

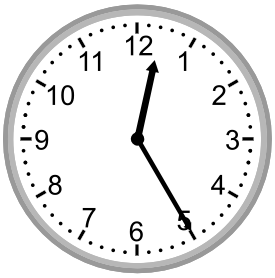

12:25

9.

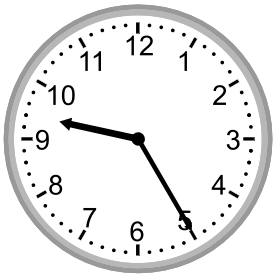

9:25

© www.k5learning.com