# Counting Edges and Vertices

Grade 2 Geometry Worksheet

**Fill in the following table.**

| Shape | Name | Number of Sides | Number of Vertices |
|---|---|---|---|
| | Triangle | | |
| | Square | | |
| | Rectangle | | |
| | Trapezoid | | |
| | Parallelogram | | |
| | Pentagon | | |
| | Hexagon | | |

## Answers

| Shape | Name | Number of Sides | Number of Vertices |
|---|---|---|---|
| | Triangle | **3** | **3** |
| | Square | **4** | **4** |
| | Rectangle | **4** | **4** |
| | Trapezoid | **4** | **4** |
| | Parallelogram | **4** | **4** |
| | Pentagon | **5** | **5** |
| | Hexagon | **6** | **6** |