Fast or slow?

Grade 1 Time Worksheet

Which takes longer? Please circle.

Putting on jacket 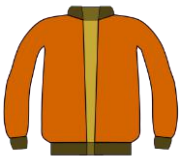	Eating breakfast 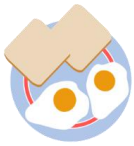

Taking school bus to school 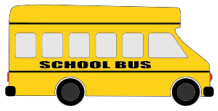	Sleep 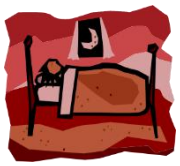

Doing homework 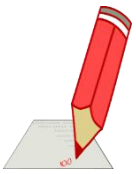	Brushing teeth 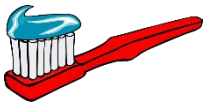

Basketball game 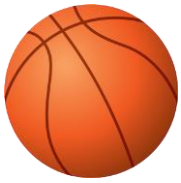	Eating snacks 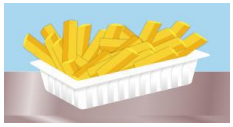

Which takes less time? Please circle.

Drawing a picture 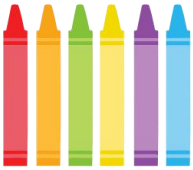	Putting on shoes 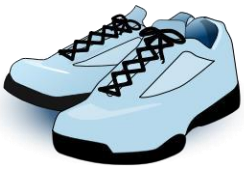

Taking a nap 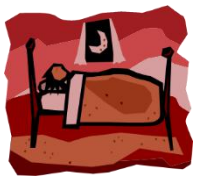	Staying in school 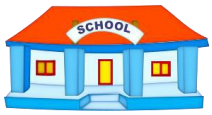

Paint a house 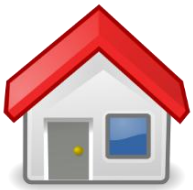	Eat a sundae 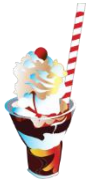

Watching TV 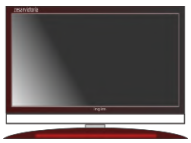	Brushing teeth 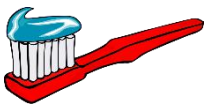

© www.k5learning.com

Answers

Which takes longer? Please circle.

Putting on jacket 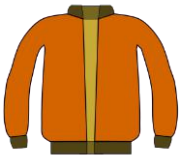	Eating breakfast 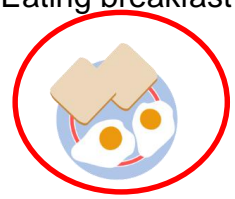
Taking school bus to school 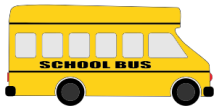	Sleep 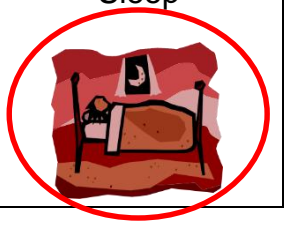
Doing homework 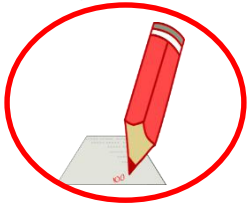	Brushing teeth 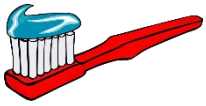
Basketball game 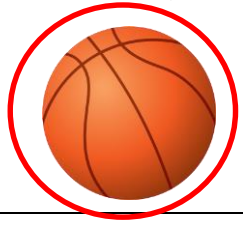	Eating snacks 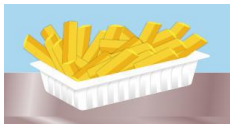

Which takes less time? Please circle.

Drawing a picture 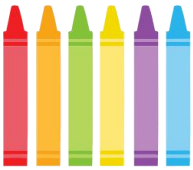	Putting on shoes 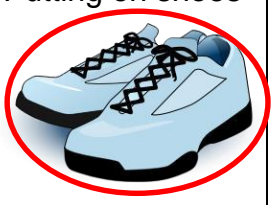
Taking a nap 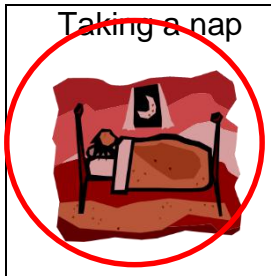	Staying in school 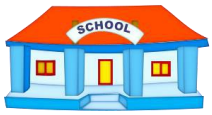
Paint a house 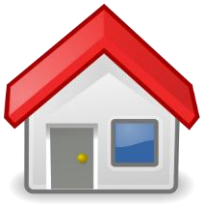	Eat a sundae 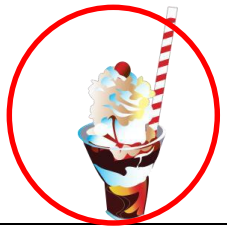
Watching TV 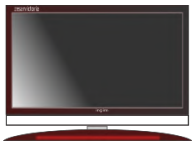	Brushing teeth 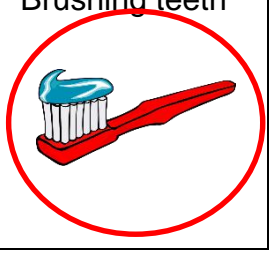

© www.k5learning.com