Telling time - quarter hours

Grade 1 Time Worksheet

Write the time below each clock.

1.

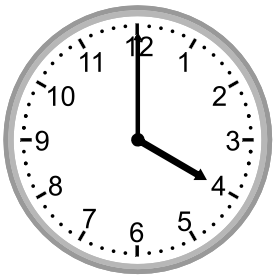

2.

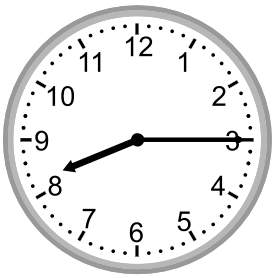

3.

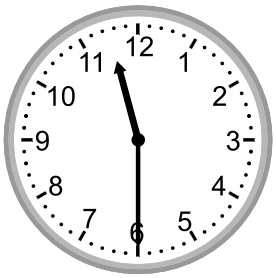

4.

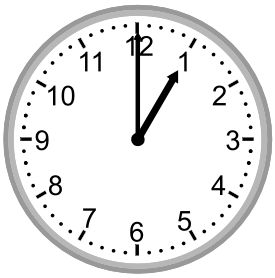

5.

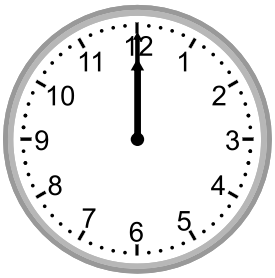

6.

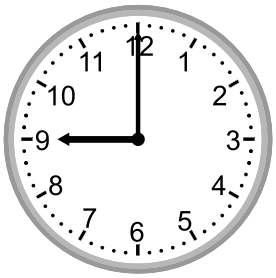

7.

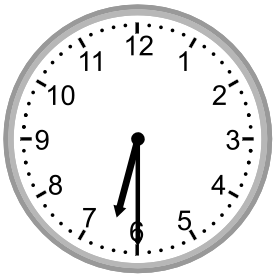

8.

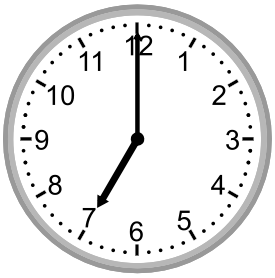

9.

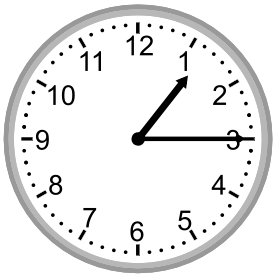

Telling time - quarter hours

Grade 1 Time Worksheet

Write the time below each clock.

1.

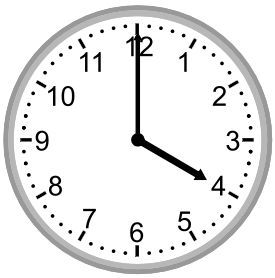

4:00

2.

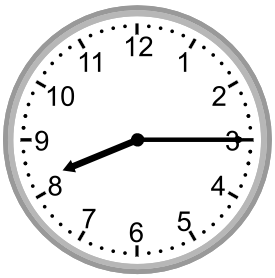

8:15

3.

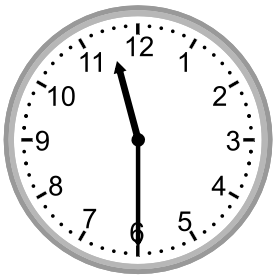

11:30

4.

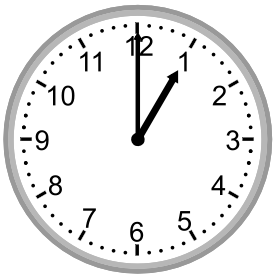

1:00

5.

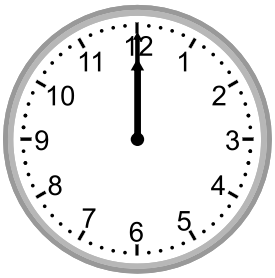

12:00

6.

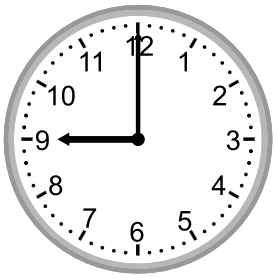

9:00

7.

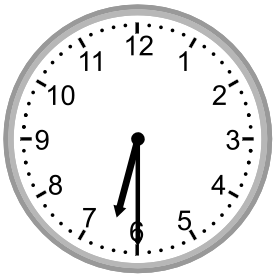

6:30

8.

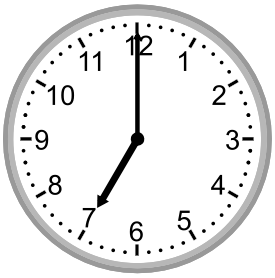

7:00

9.

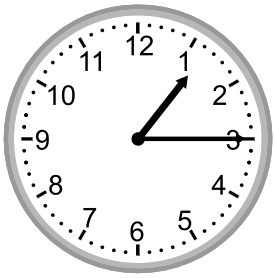

1:15