Telling time - quarter hours

Grade 1 Time Worksheet

Write the time below each clock.

1.

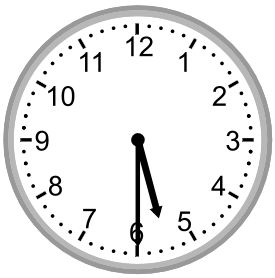

2.

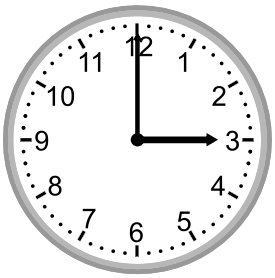

3.

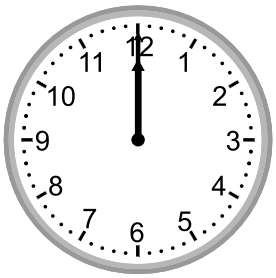

4.

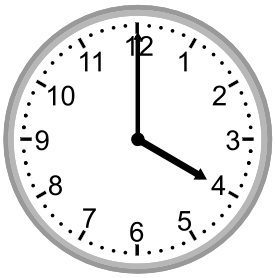

5.

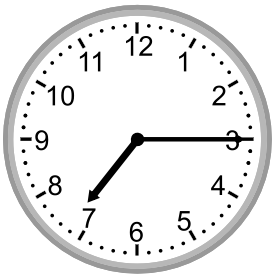

6.

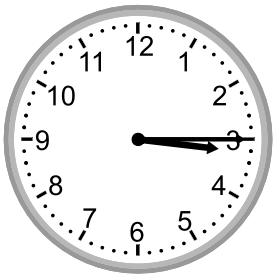

7.

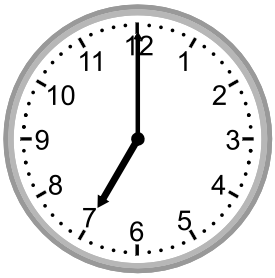

8.

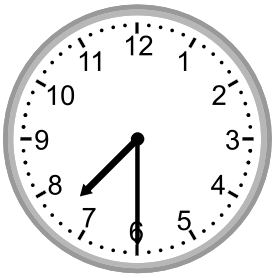

9.

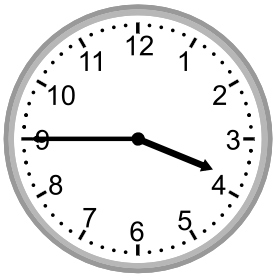

Telling time - quarter hours

Grade 1 Time Worksheet

Write the time below each clock.

1.

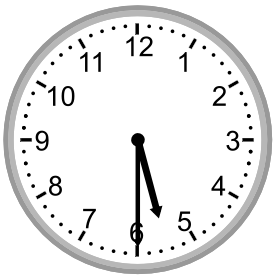

5:30

2.

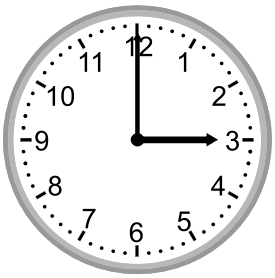

3:00

3.

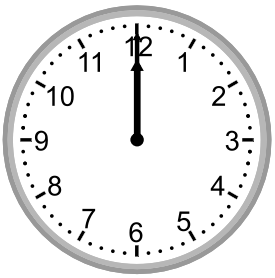

12:00

4.

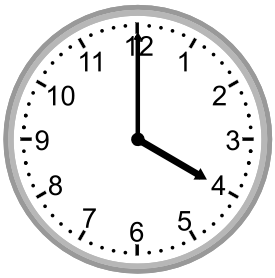

4:00

5.

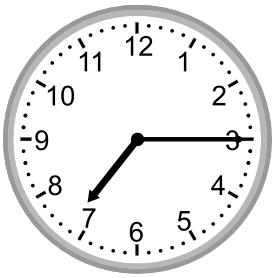

7:15

6.

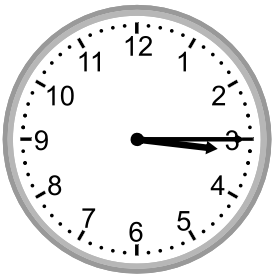

3:15

7.

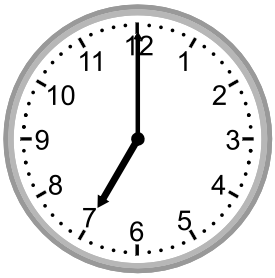

7:00

8.

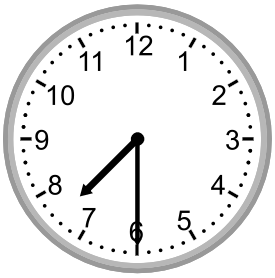

7:30

9.

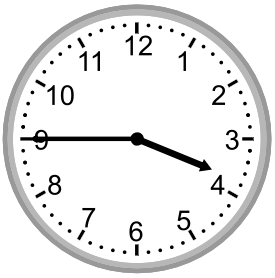

3:45