Telling time - quarter hours

Grade 1 Time Worksheet

Write the time below each clock.

1.

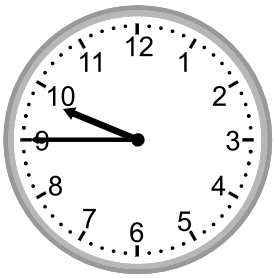

2.

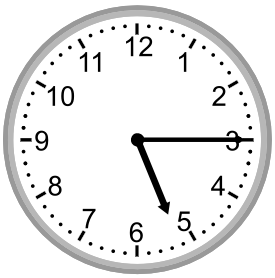

3.

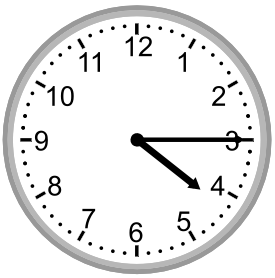

4.

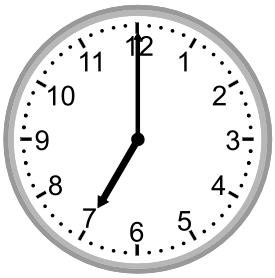

5.

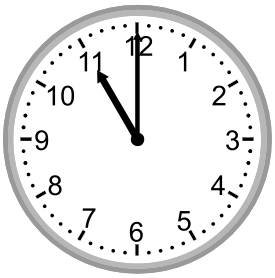

6.

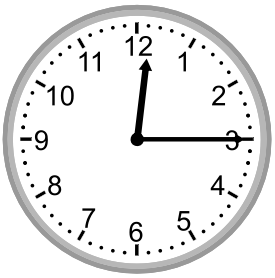

7.

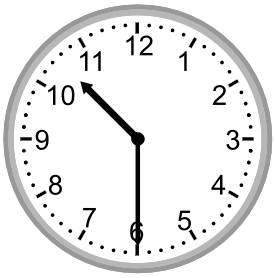

8.

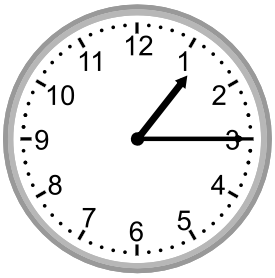

9.

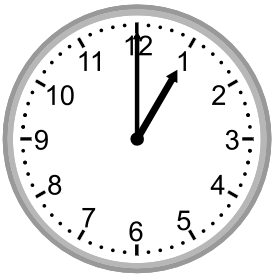

Telling time - quarter hours

Grade 1 Time Worksheet

Write the time below each clock.

1.

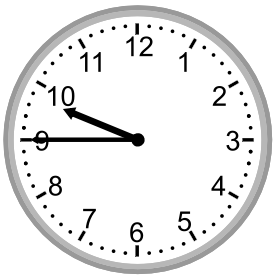

9:45

2.

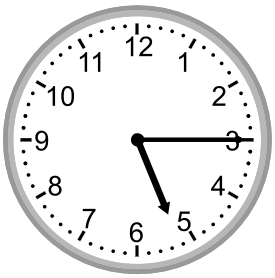

5:15

3.

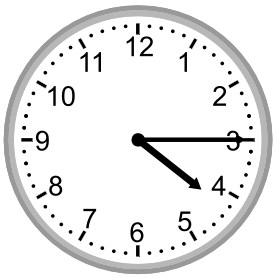

4:15

4.

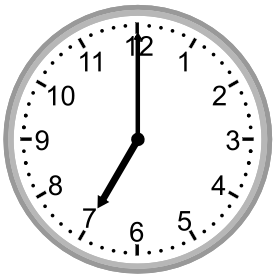

7:00

5.

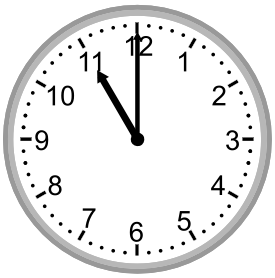

11:00

6.

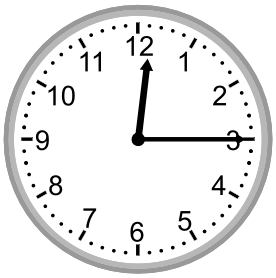

12:15

7.

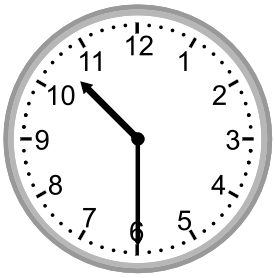

10:30

8.

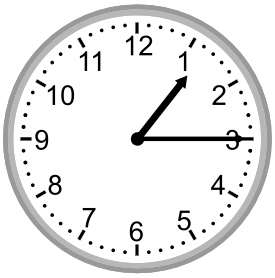

1:15

9.

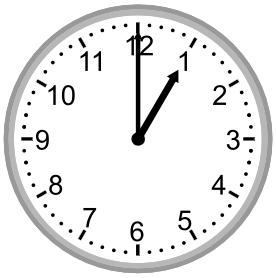

1:00