Telling time - quarter hours

Grade 1 Time Worksheet

Write the time below each clock.

1.

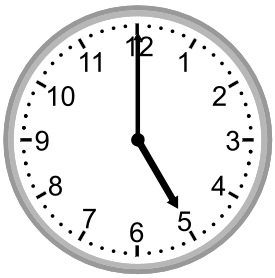

2.

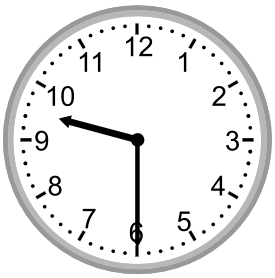

3.

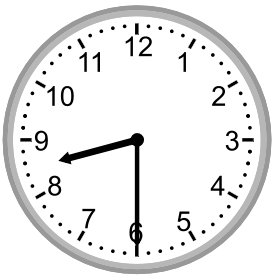

4.

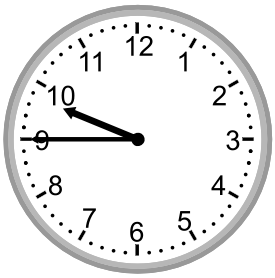

5.

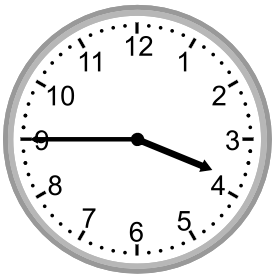

6.

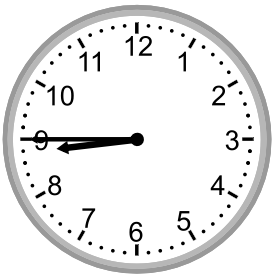

7.

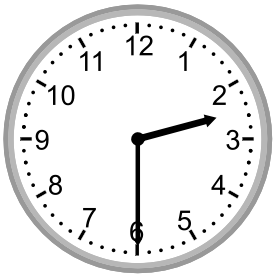

8.

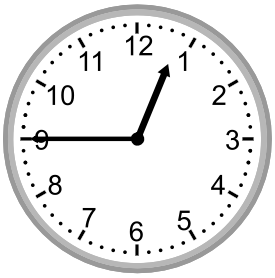

9.

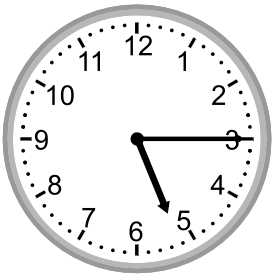

Telling time - quarter hours

Grade 1 Time Worksheet

Write the time below each clock.

1. 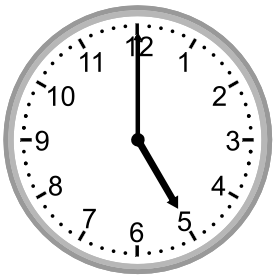

5:00

2. 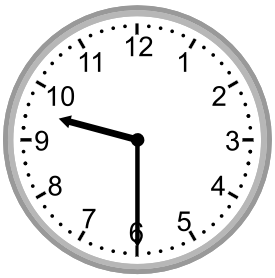

9:30

3. 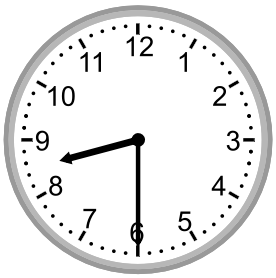

8:30

4. 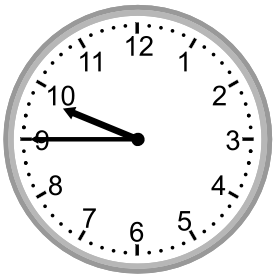

9:45

5. 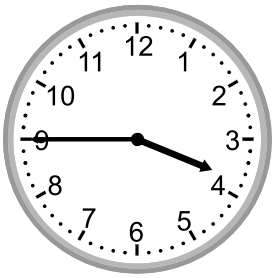

3:45

6. 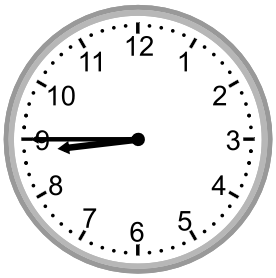

8:45

7. 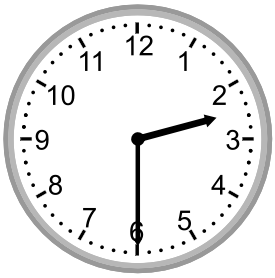

2:30

8. 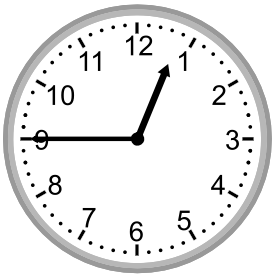

12:45

9. 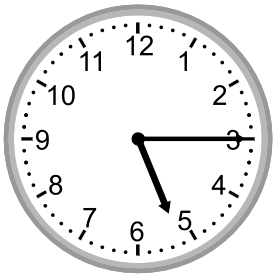

5:15