Telling time - half hours

Grade 1 Time Worksheet

Write the time below each clock.

1.

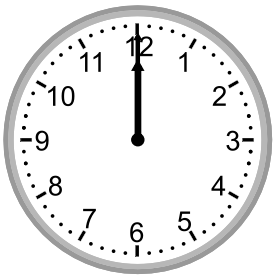

2.

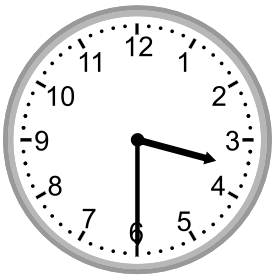

3.

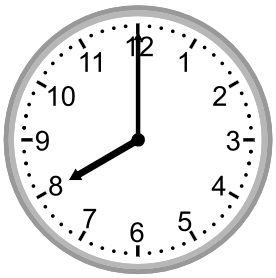

4.

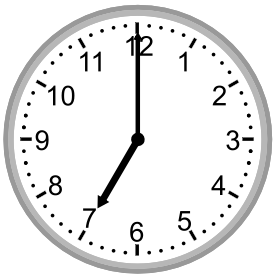

5.

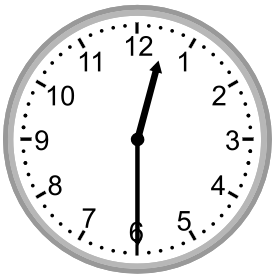

6.

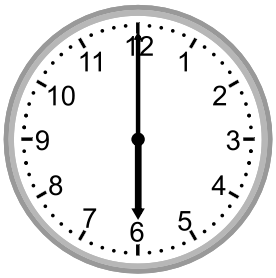

7.

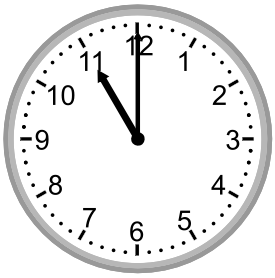

8.

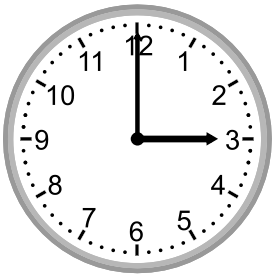

9.

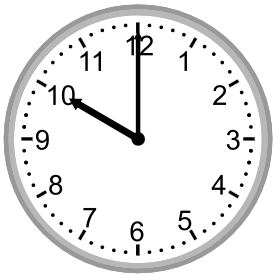

Telling time - half hours

Grade 1 Time Worksheet

Write the time below each clock.

1. 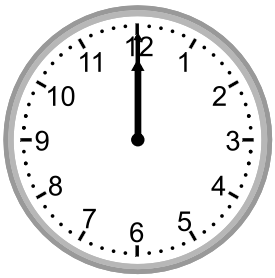

12:00

2. 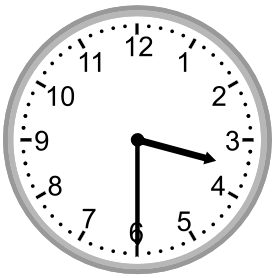

3:30

3. 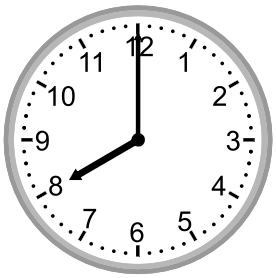

8:00

4. 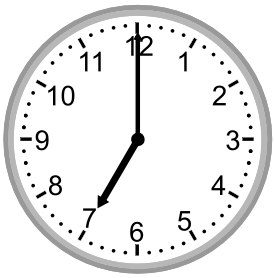

7:00

5. 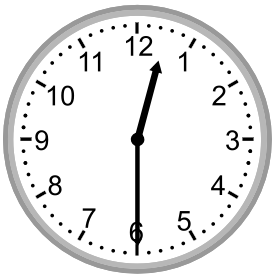

12:30

6. 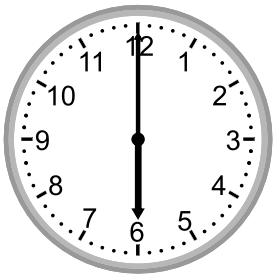

6:00

7. 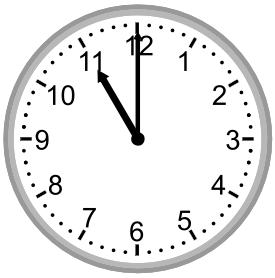

11:00

8. 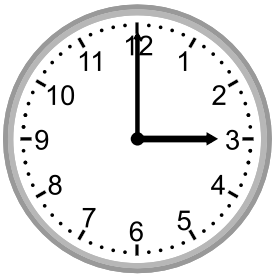

3:00

9. 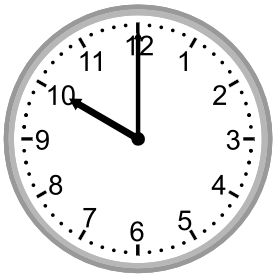

10:00