More than, less than or equal to (<, >, =)

Grade 1 Comparing Numbers Worksheet

Count the objects. Write the numbers. Write the symbol.

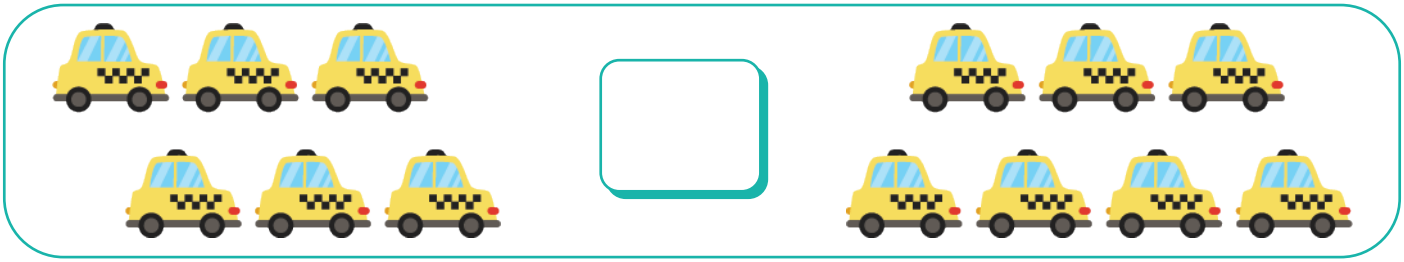

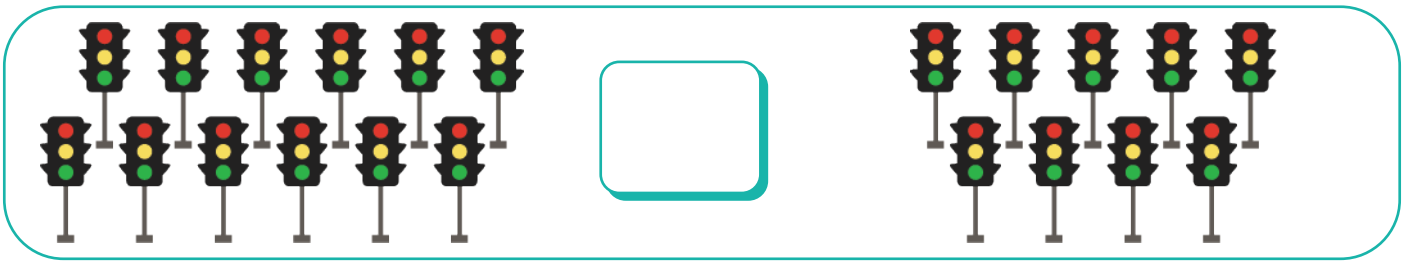

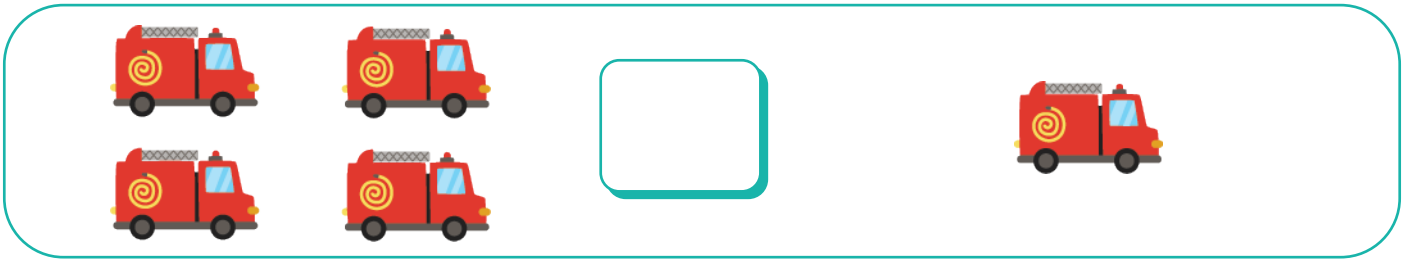

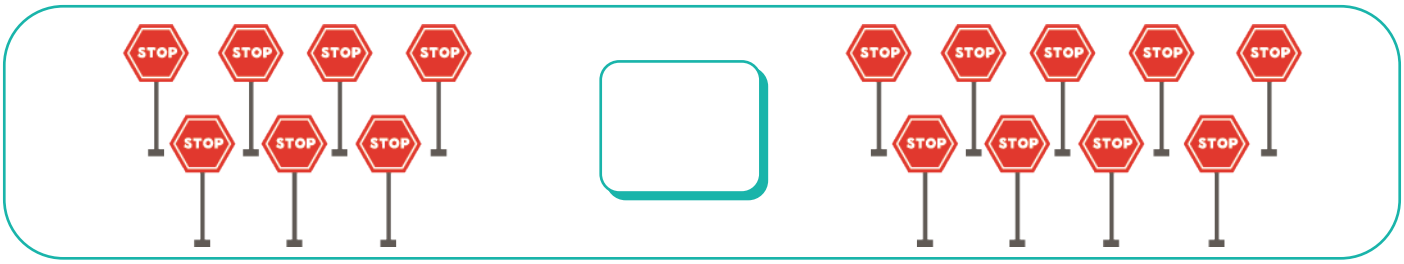

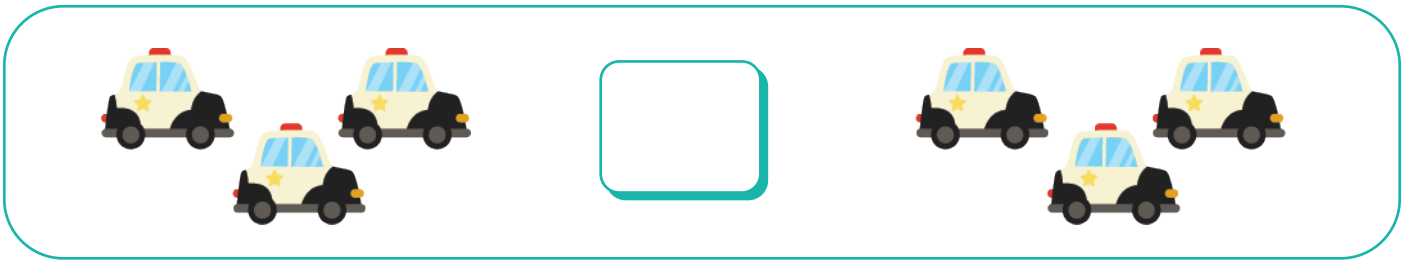

© www.k5learning.com

Answers

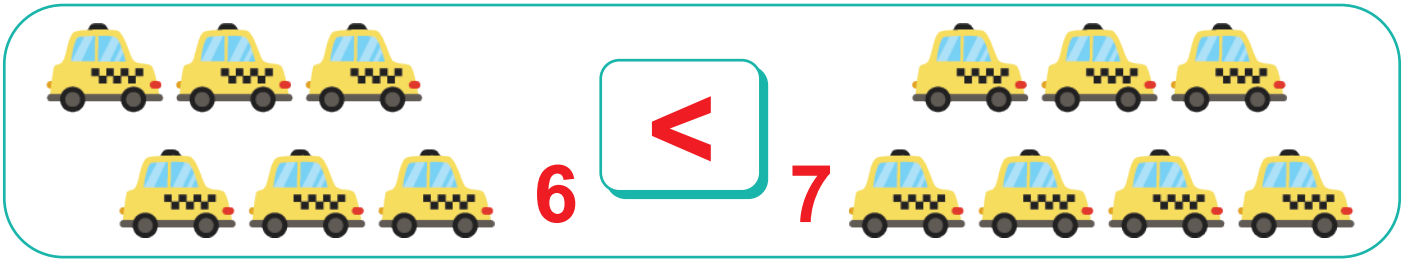

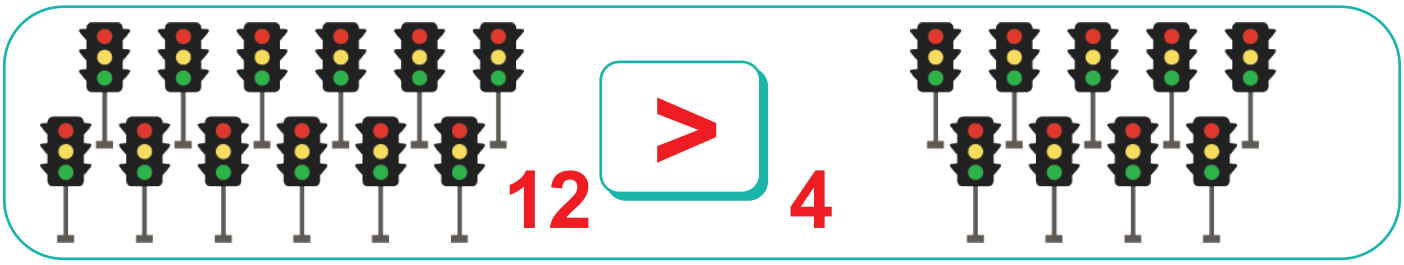

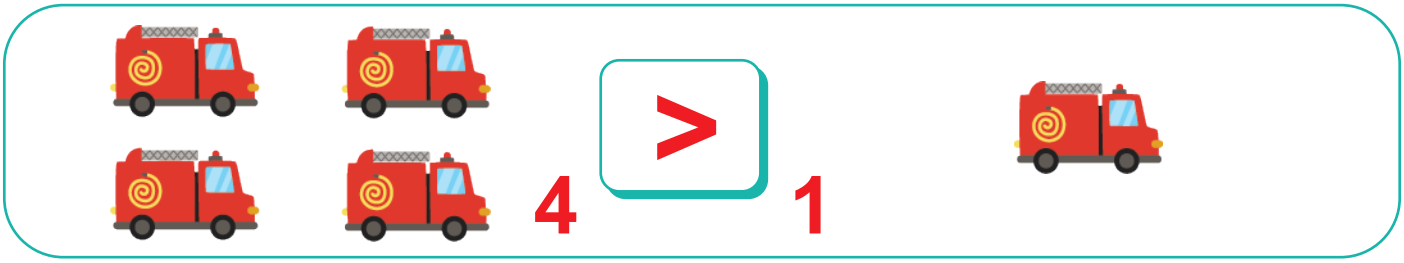

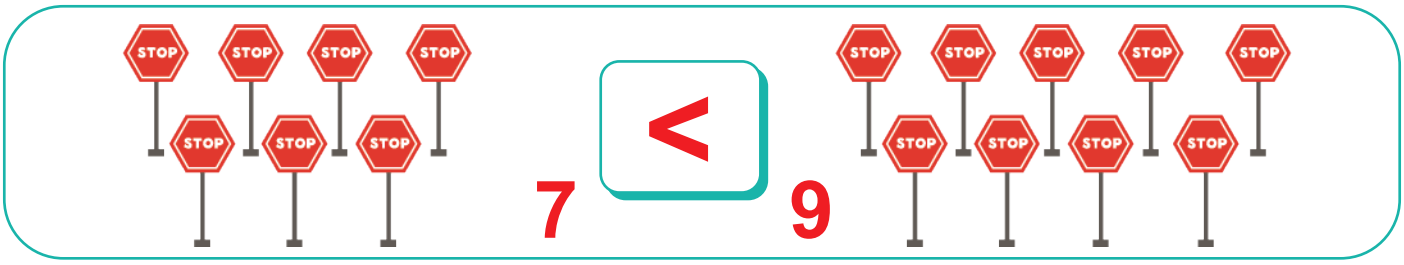

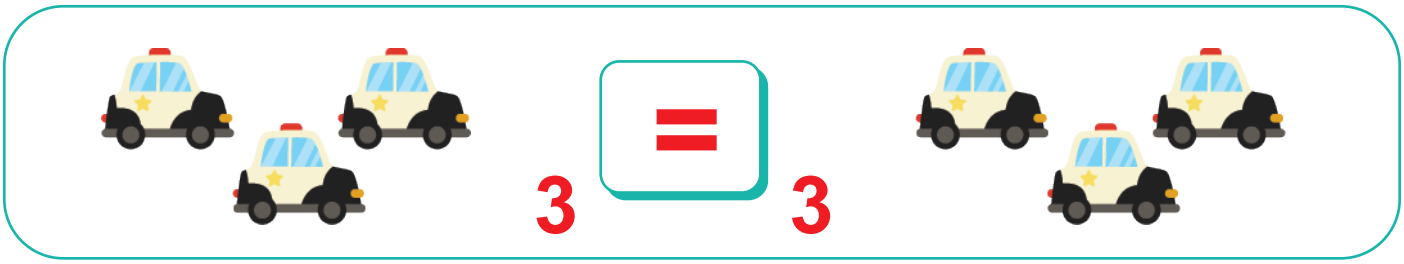

© www.k5learning.com