Elapsed time - one hour

Grade 1 Time Worksheet

Draw the clock hands to show the time it will be after one hour.

1.

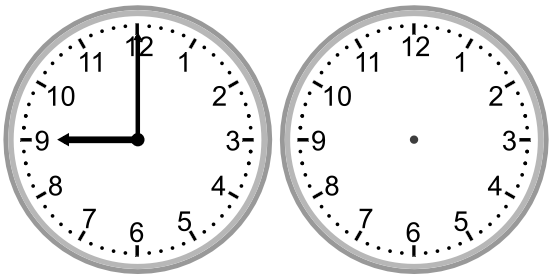

What time will it be in 1 hour?

2.

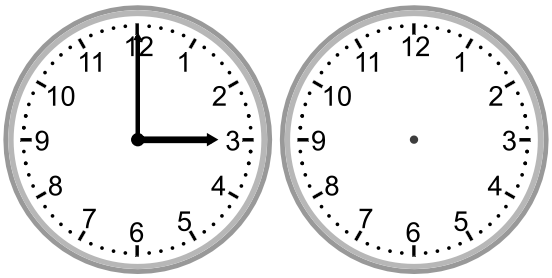

What time will it be in 1 hour?

3.

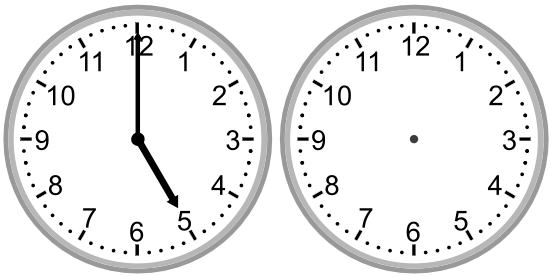

What time will it be in 1 hour?

4.

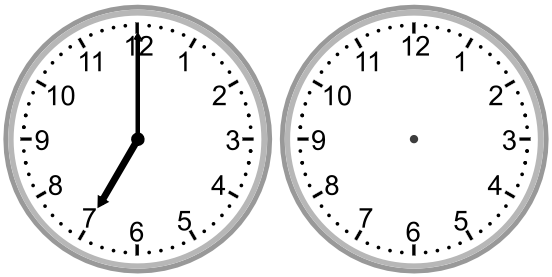

What time will it be in 1 hour?

5.

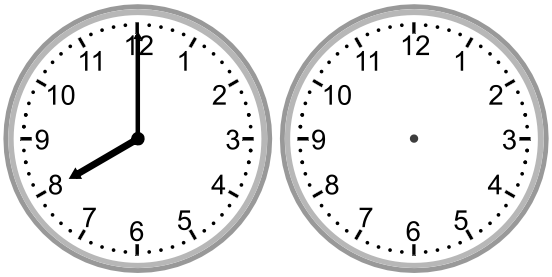

What time will it be in 1 hour?

6.

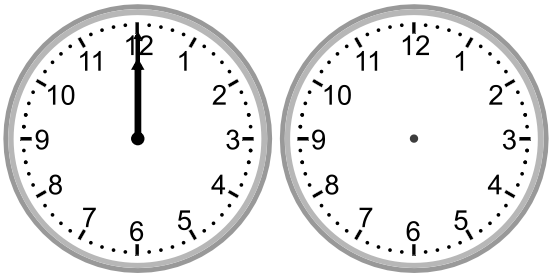

What time will it be in 1 hour?

© www.k5learning.com

Elapsed time - one hour

Grade 1 Time Worksheet

Answers:

1.

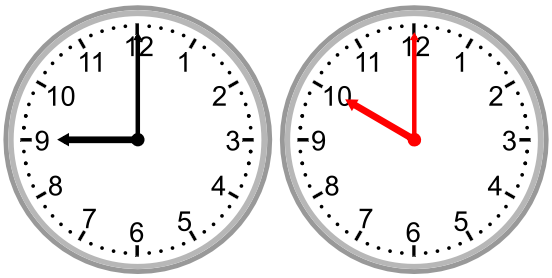

What time will it be in 1 hour?

2.

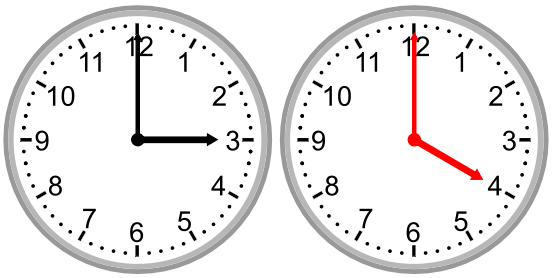

What time will it be in 1 hour?

3.

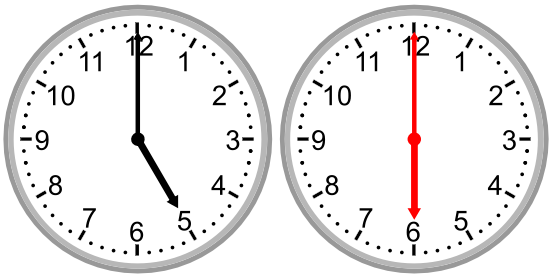

What time will it be in 1 hour?

4.

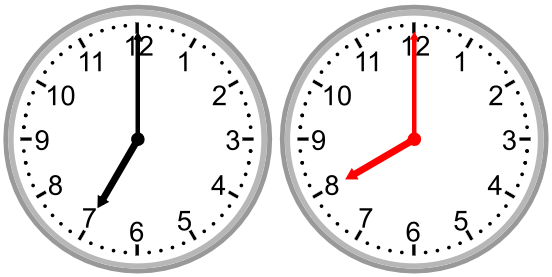

What time will it be in 1 hour?

5.

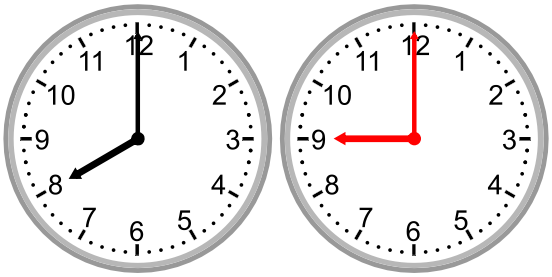

What time will it be in 1 hour?

6.

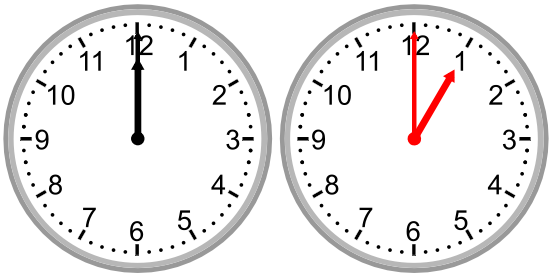

What time will it be in 1 hour?

© www.k5learning.com