Tally marks for shapes

Data and Graphing Worksheet

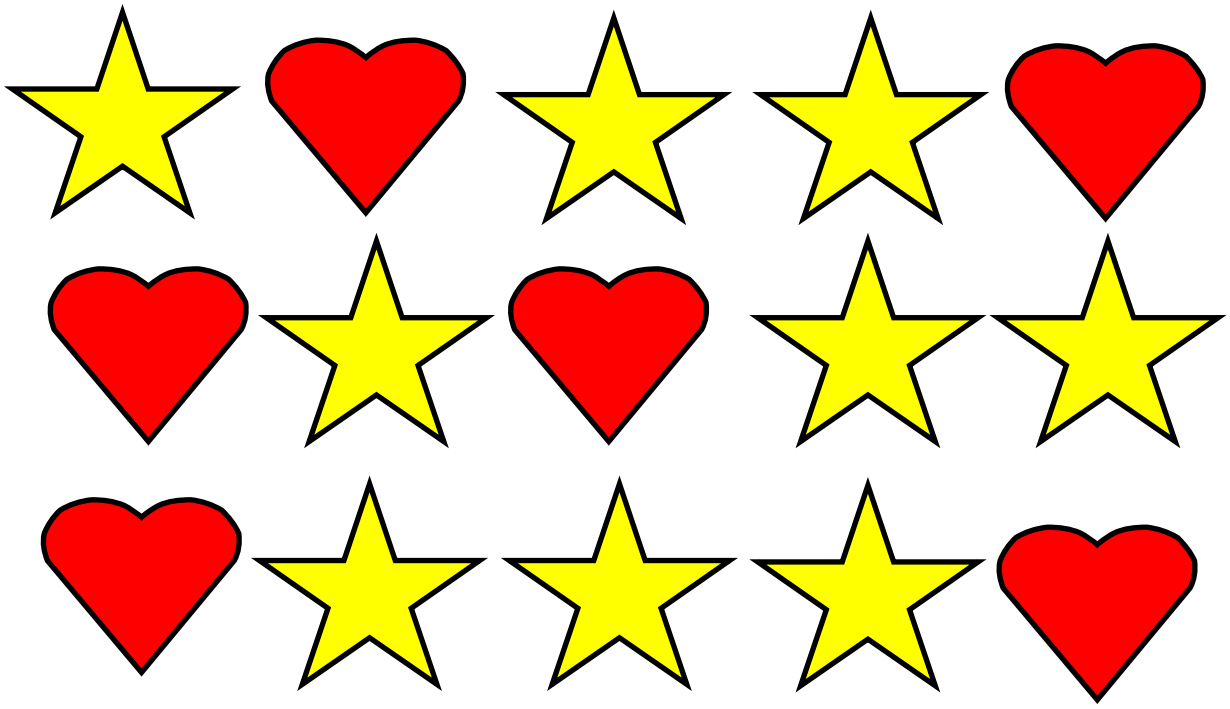

Cross out the shapes, adding tally marks to the table.

Write the total number of each shape.

Shape	Tally marks	Total
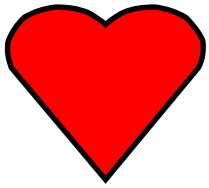		
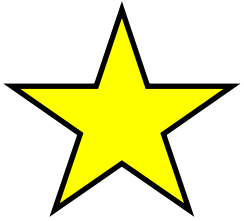		

© www.k5learning.com

Answers

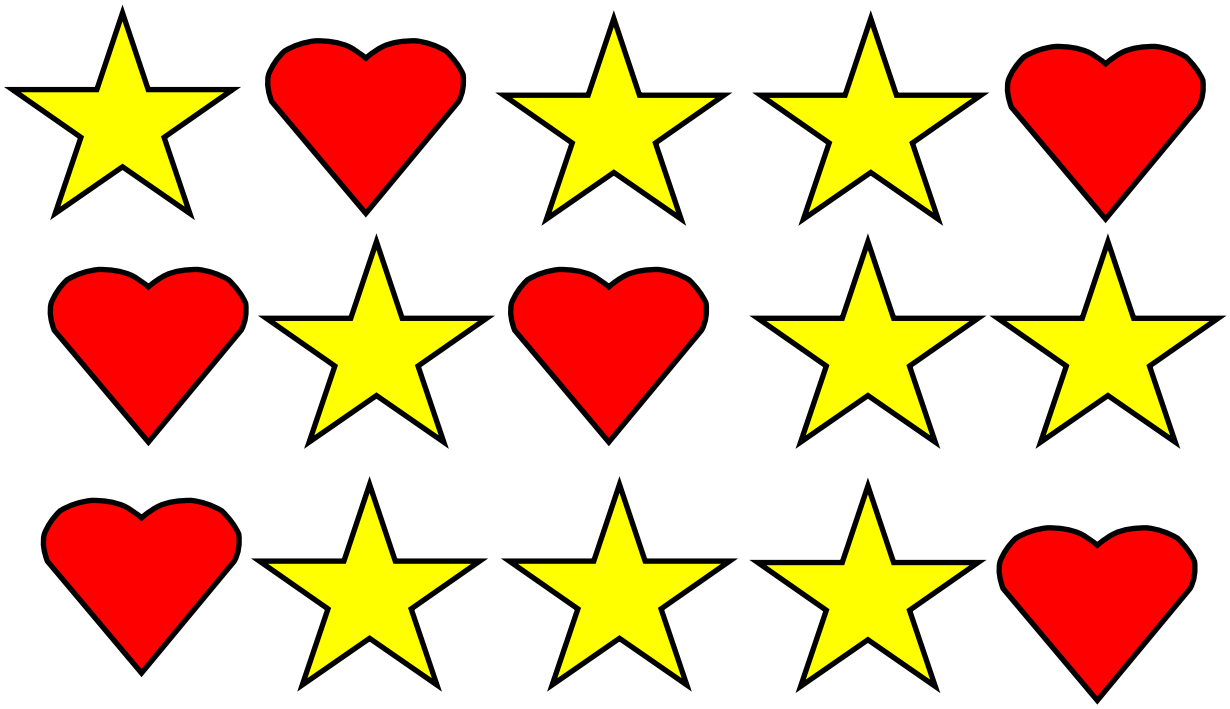

Shape	Tally marks	Total
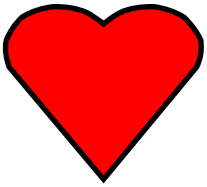	𝍸 |	6
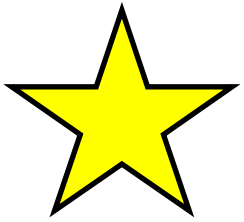	𝍸 ||||	9

© www.k5learning.com