Drawing tally marks

Data and Graphing Worksheet

Draw tally marks for each number.

	=	9
	=	5
	=	7
	=	2
	=	10

© www.k5learning.com

Answers

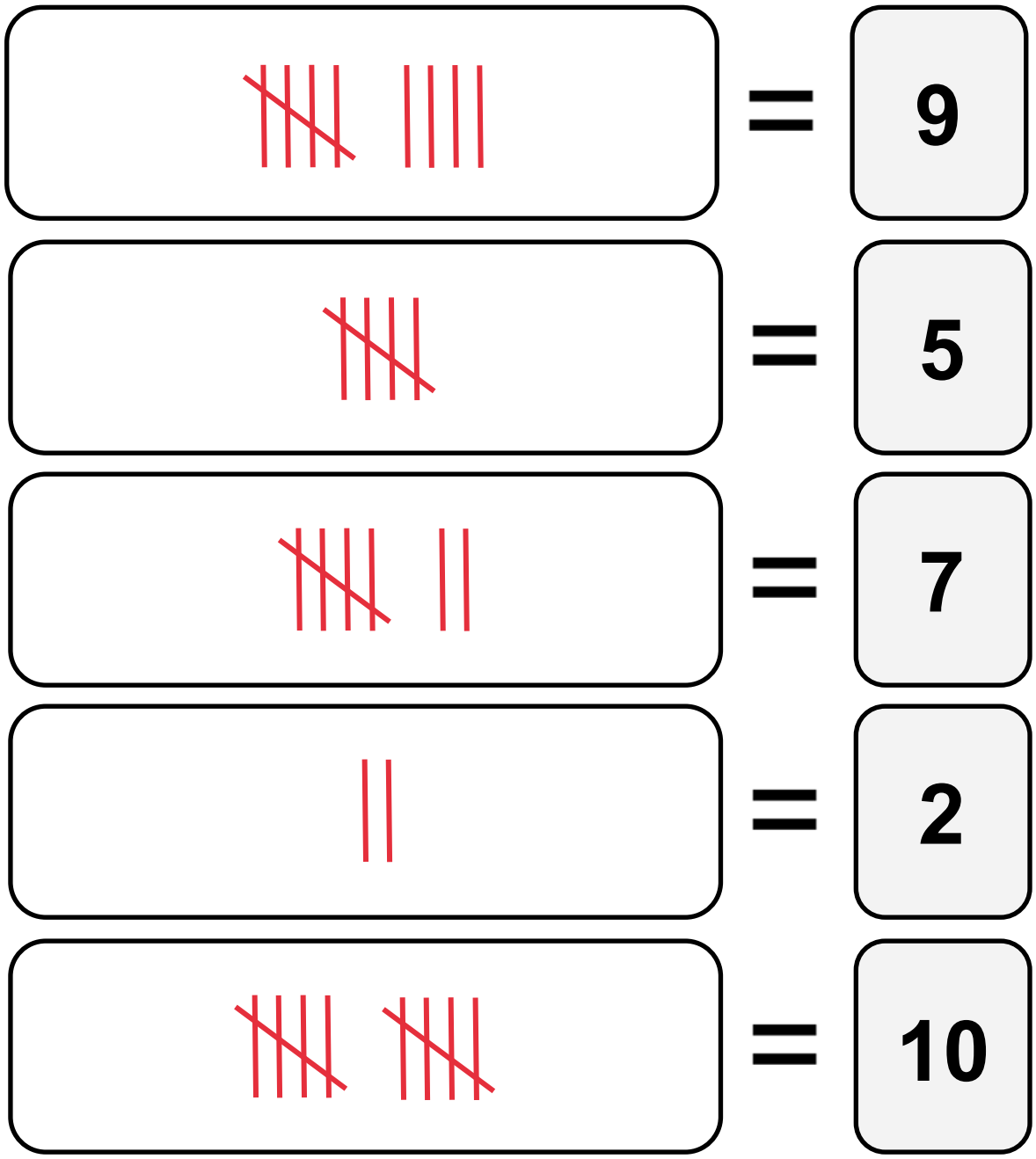

© www.k5learning.com