Sort and count the shapes

Data and Graphing Worksheet

Count how many of each type there are.

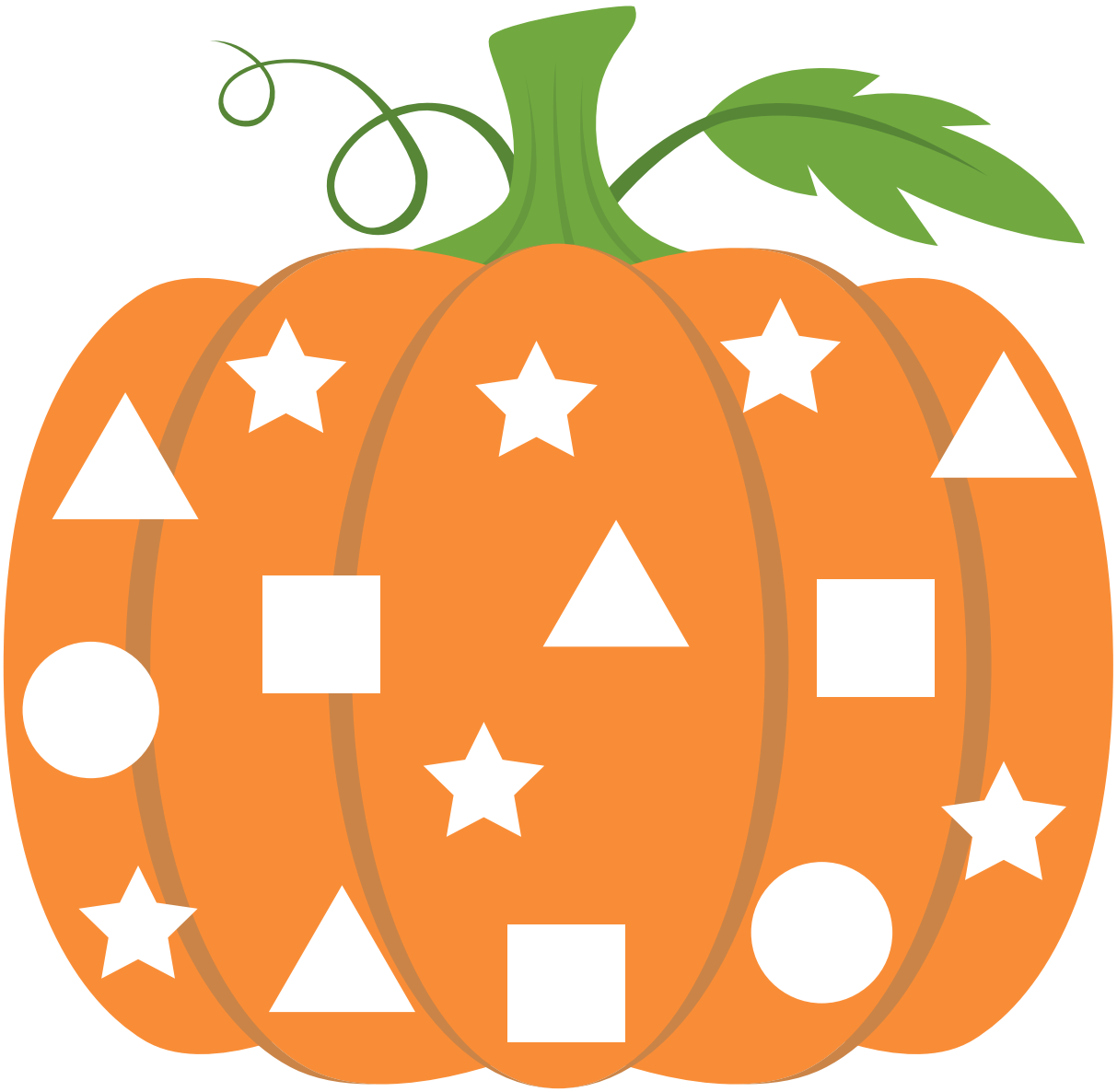

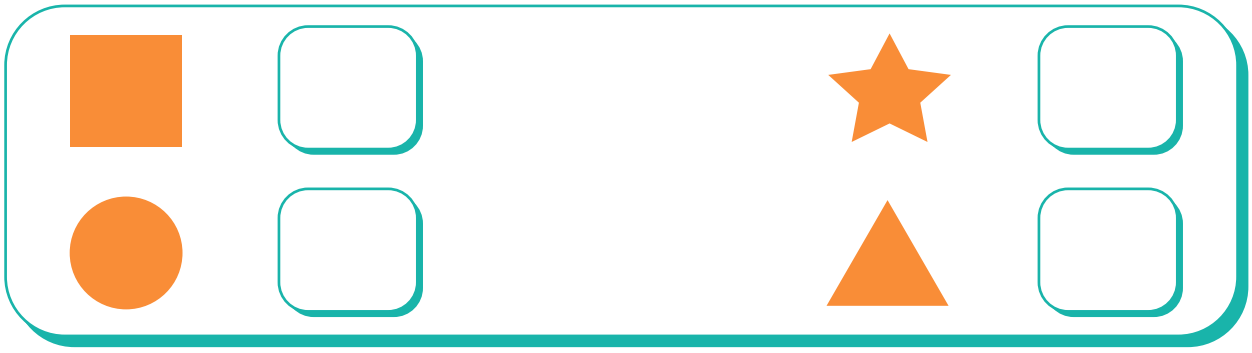

© www.k5learning.com

Answers

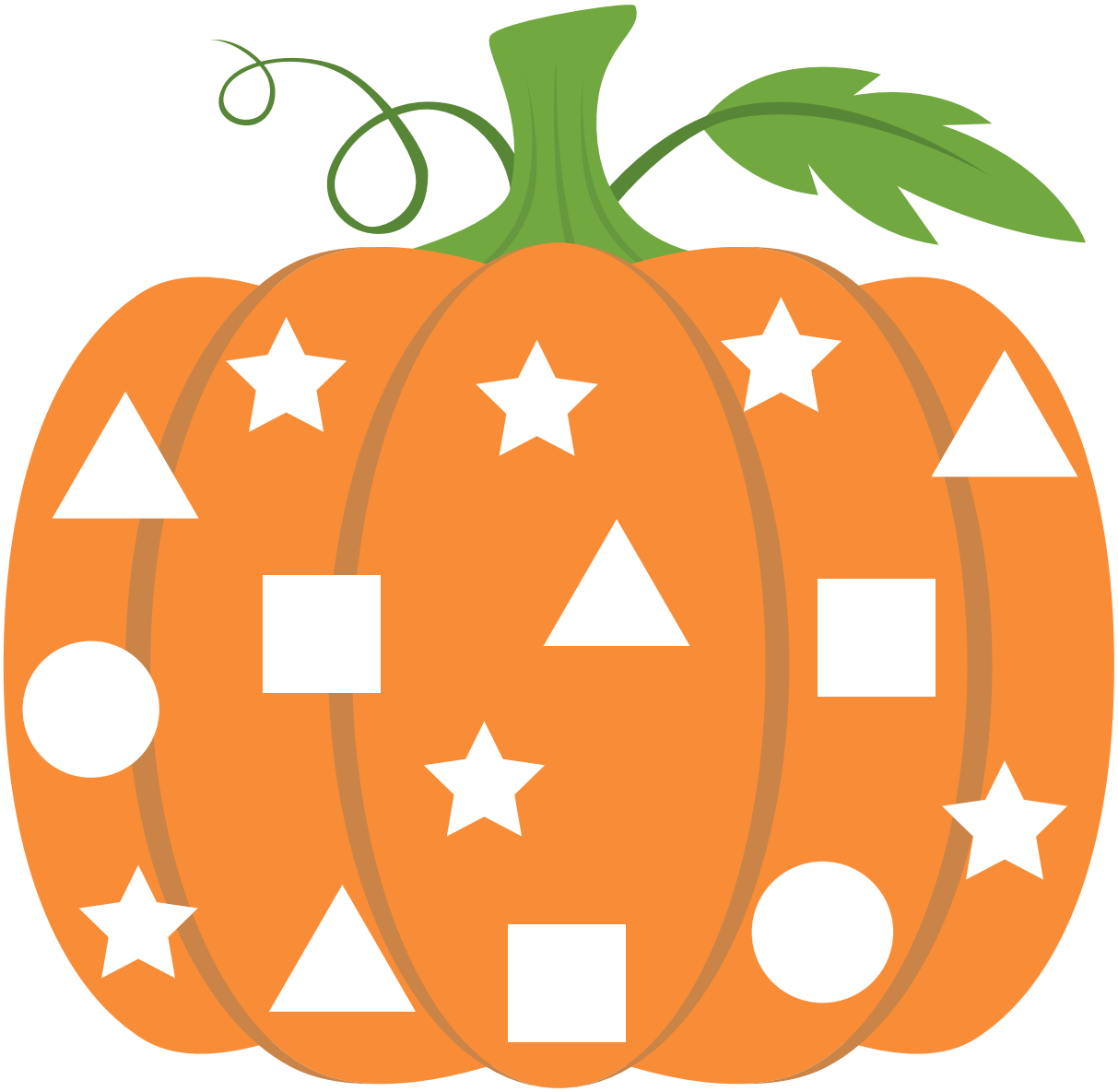

■	3	★	6
●	2	▲	4

© www.k5learning.com