Favorite flower bar graph

Data and Graphing Worksheet

A group of kids voted for their favorite flowers.

Create a bar graph and answer the questions.

Type of flower	Number of votes
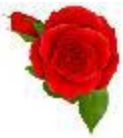 Rose	4
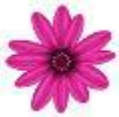 Daisy	2
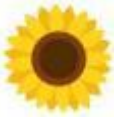 Sunflower	6

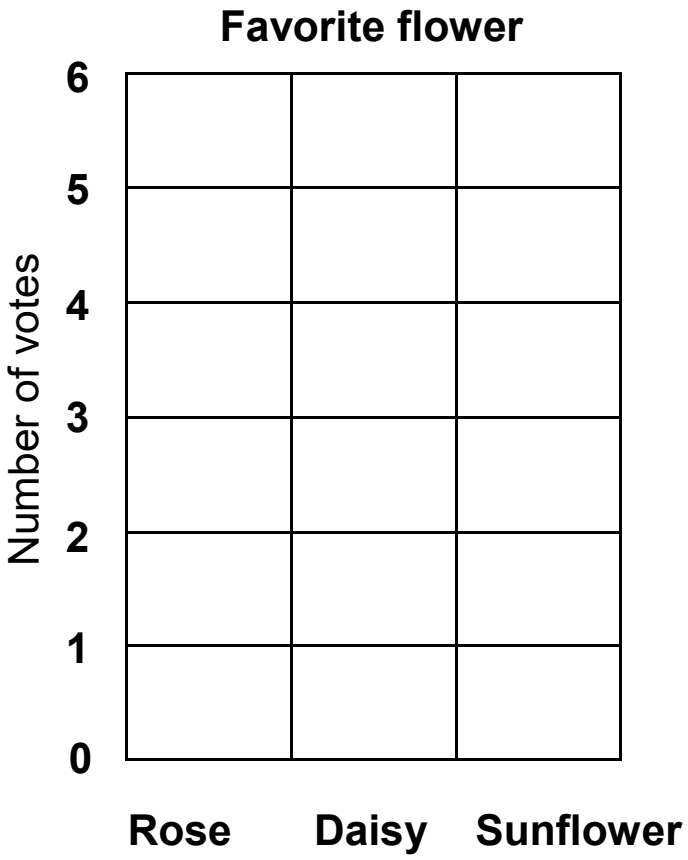

1. Which flower got the most votes? _____

2. Which flower got the fewest votes? _____

3. How many more votes did the rose have than the daisy? _____

4. How many votes were there in all? _____

© www.k5learning.com

Answers

Type of flower	Number of votes
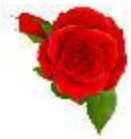 Rose	4
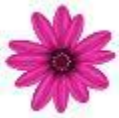 Daisy	2
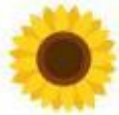 Sunflower	6

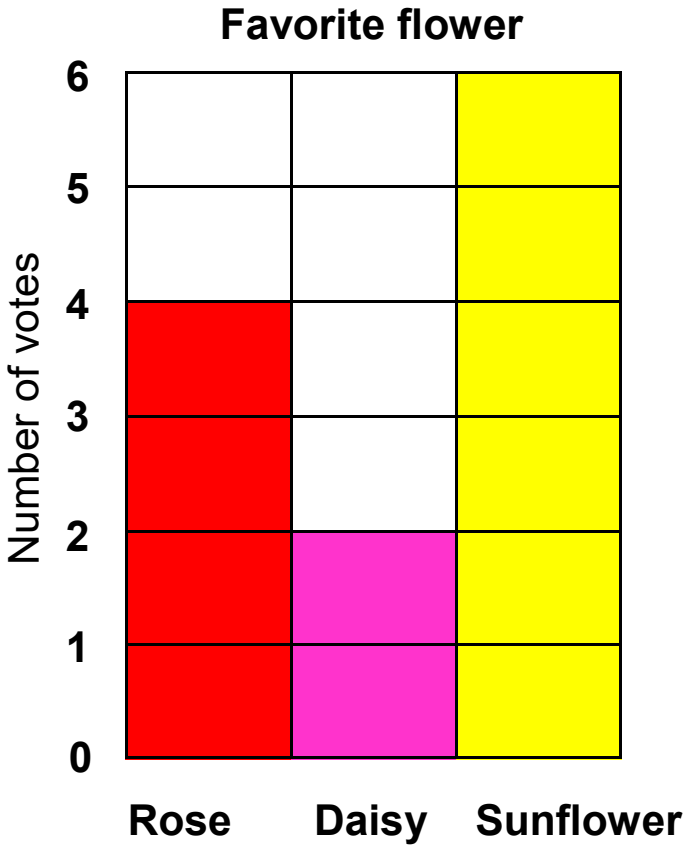

Which flower got the most votes?	sunflower
Which flower got the fewest votes?	daisy
How many more votes did the rose have than the daisy?	2
How many votes were there in all?	12

© www.k5learning.com