Creating groups of 10

Grade 1 Base Ten Blocks Worksheet

Draw loops around sets of 10 blocks.

Redraw the blocks as sets of ten. Write the number.

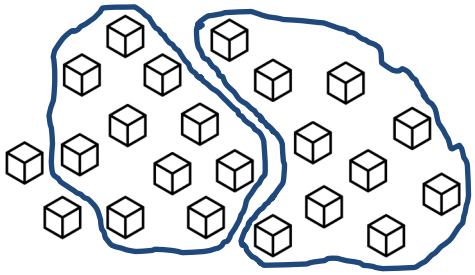	=	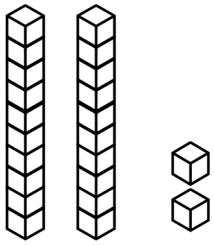	= 22
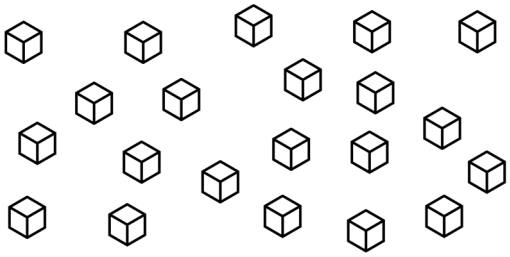	=		= ____
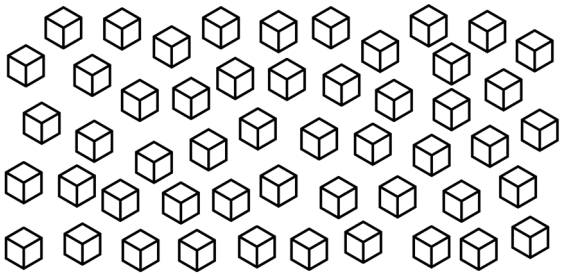	=		= ____
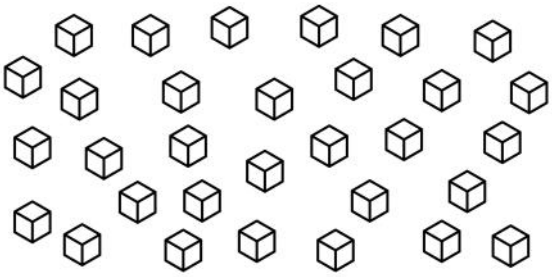	=		= ____
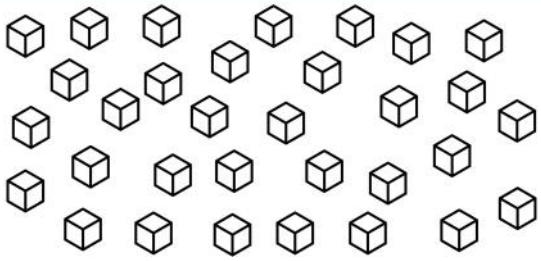	=		= ____

© www.k5learning.com