Measure heights in non-standard units

Kindergarten Measurement Worksheet

How many squares tall is each dinosaur? Color the squares!

5	
4	
3	
2	
1	

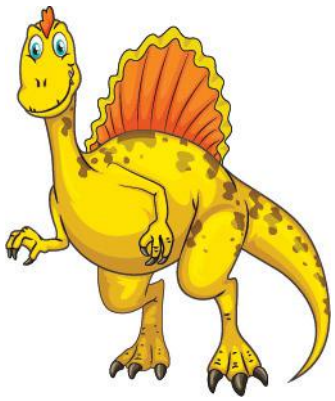

5	
4	
3	
2	
1	

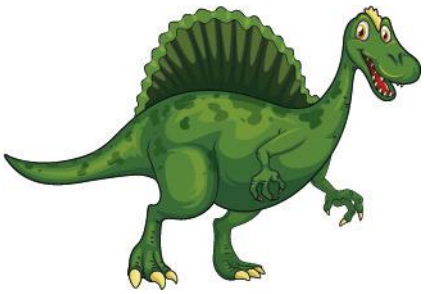

5	
4	
3	
2	
1	

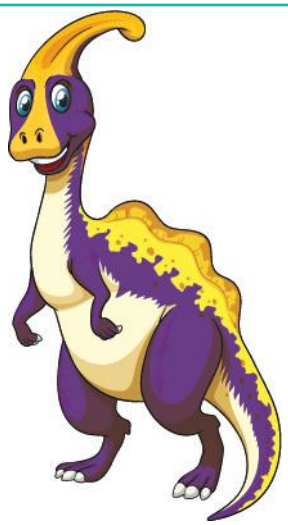

5	
4	
3	
2	
1	

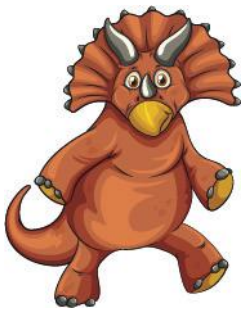

© www.k5learning.com