Counting pennies and nickels

Kindergarten Money Worksheet

Count the coins and match their value to the amounts shown.

1. 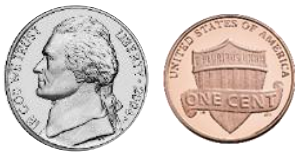

- •
- 11¢

2. 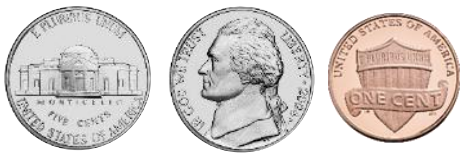

- •
- 13¢

3. 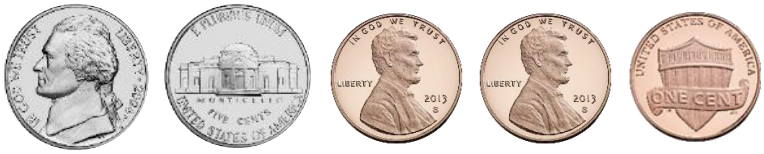

- •
- 16¢

4. 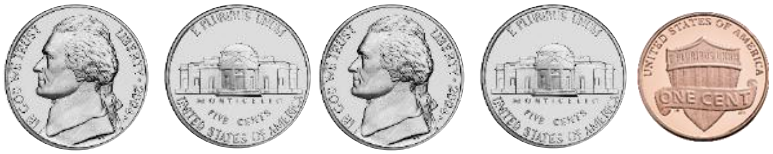

- •
- 6¢

5. 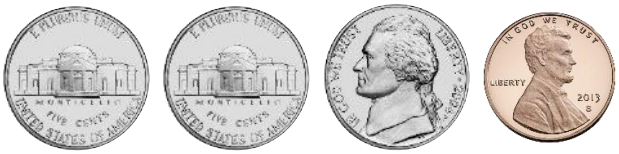

- •
- 9¢

6. 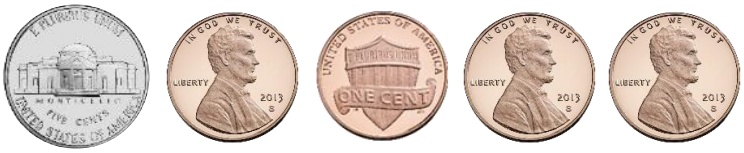

- •
- 21¢

© www.k5learning.com

Counting pennies and nickels

Kindergarten Money Worksheet

Answers:

1. 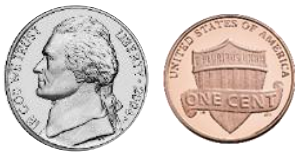

2. 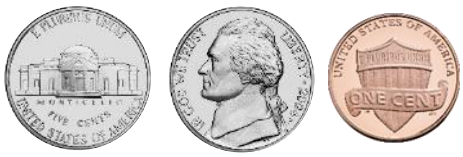

3. 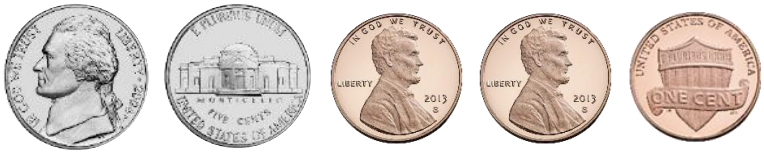

4. 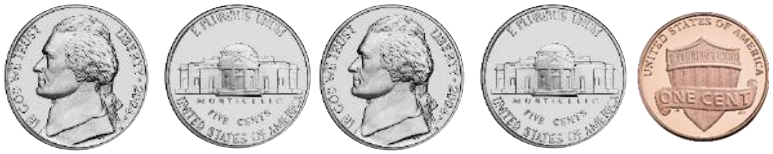

5. 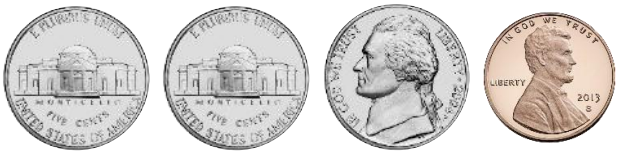

6. 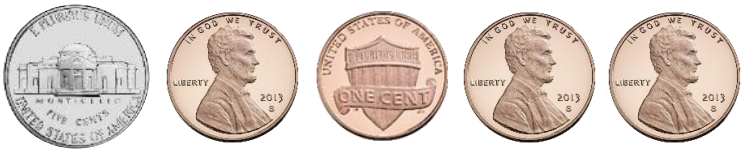

11¢

13¢

16¢

6¢

9¢

21¢

© www.k5learning.com