Most / least objects

Kindergarten Numbers Worksheet

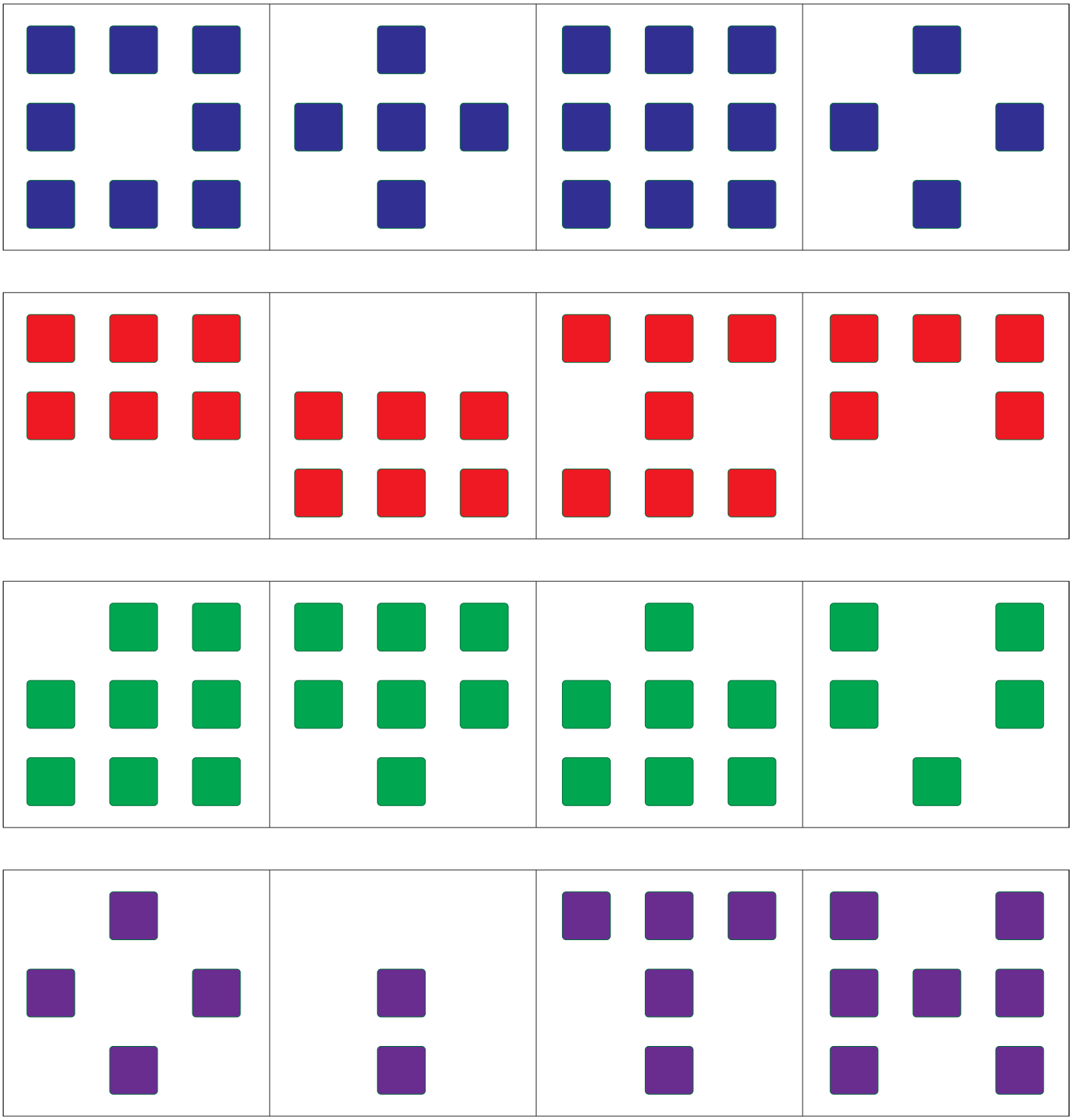

Circle the group with the most squares.
Cross out the group with the least squares.

© www.k5learning.com