Addition equations

Kindergarten Addition Worksheet

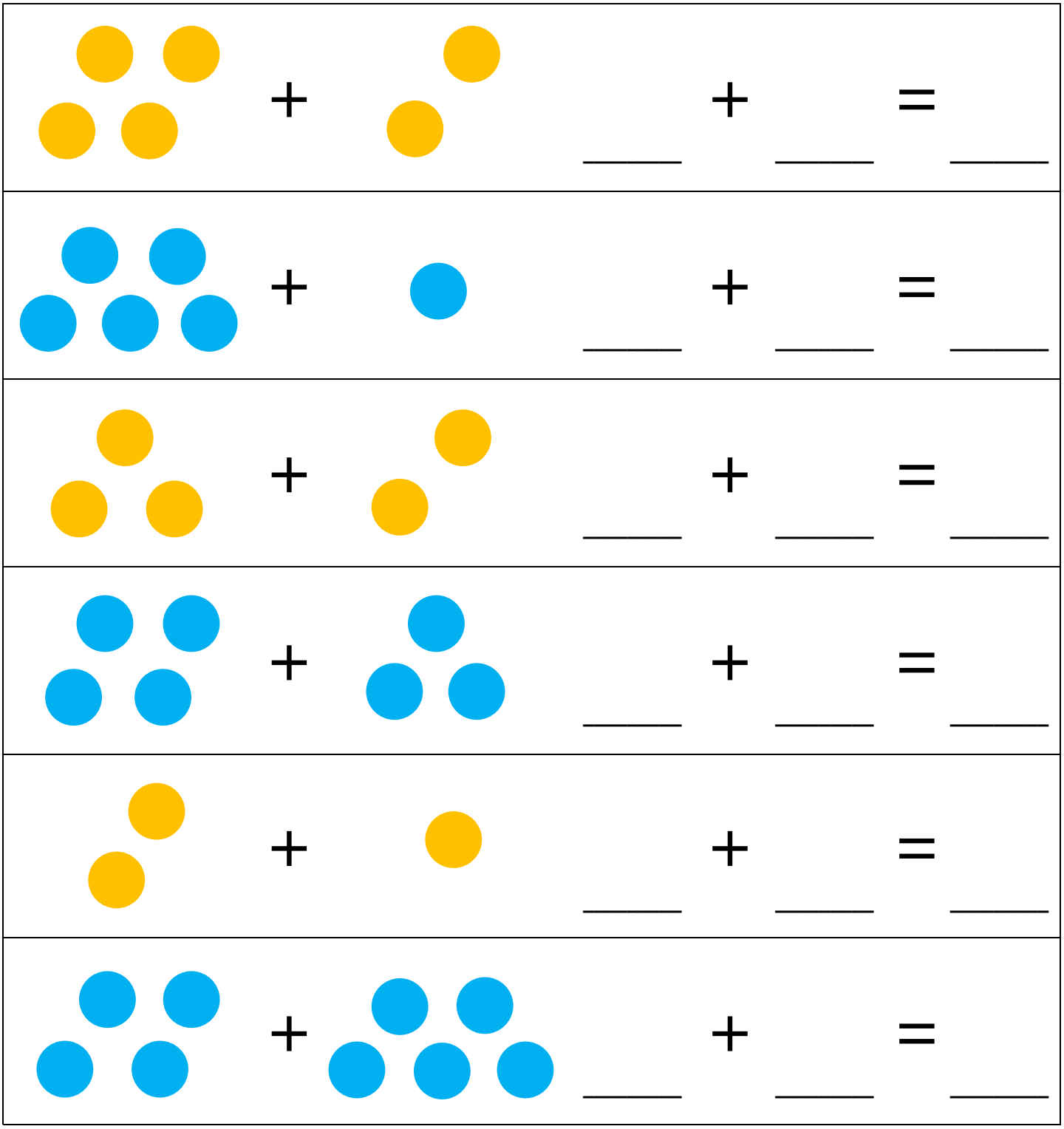

Count the circles. Write the numbers and find the sum.

© www.k5learning.com