Addition equations

Kindergarten Addition Worksheet

Count the circles. Write the numbers and find the sum.

	+		____	+	____	=	____
	+		____	+	____	=	____
	+		____	+	____	=	____
	+		____	+	____	=	____
	+		____	+	____	=	____
	+		____	+	____	=	____

© www.k5learning.com